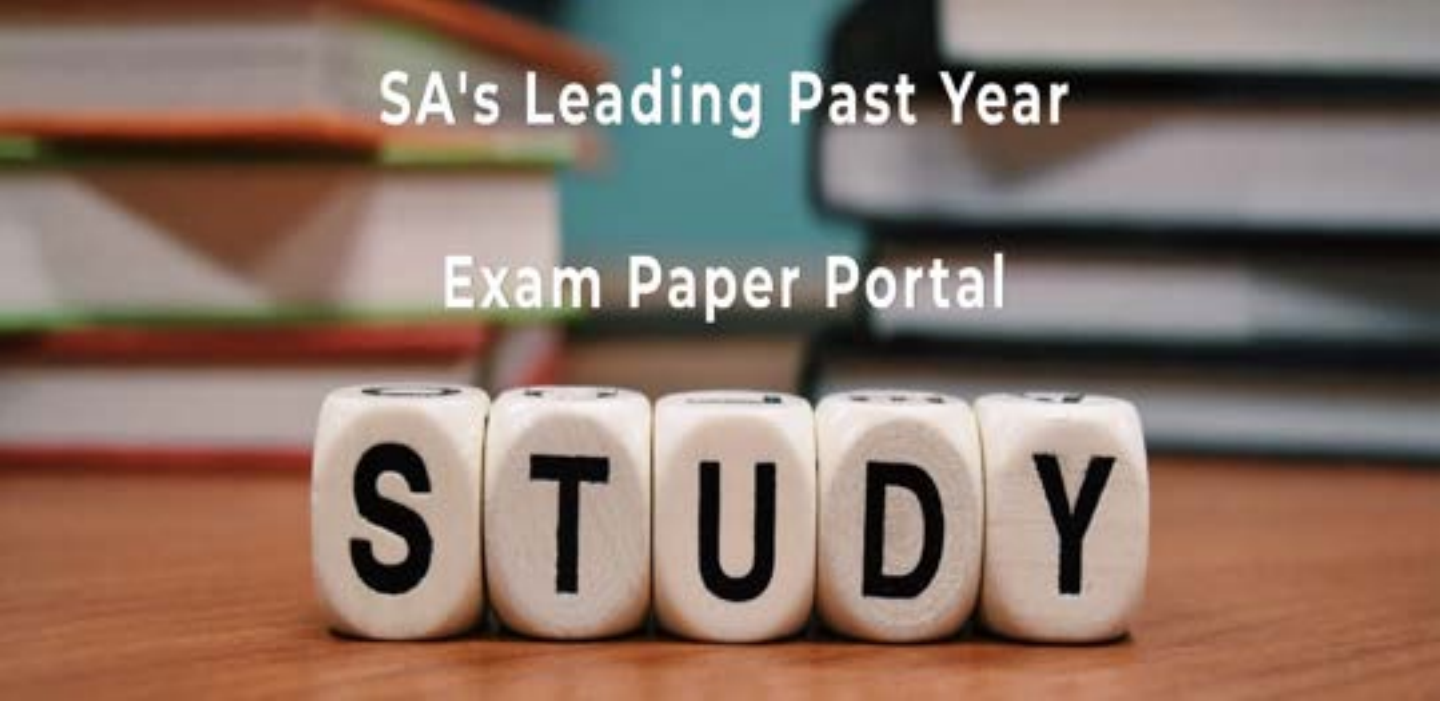


You have Downloaded, yet Another Great Resource to assist you with your Studies ☺

Thank You for Supporting SA Exam Papers

Your Leading Past Year Exam Paper Resource Portal

Visit us @ www.saexampapers.co.za

SA EXAM PAPERS

basic education

Department:
Basic Education
**REPUBLIC OF SOUTH AFRICA**

# NATIONAL SENIOR CERTIFICATE

## GRADE 12

## ENGINEERING GRAPHICS AND DESIGN P1

## FEBRUARY/MARCH 2015

## MEMORANDUM

**MARKS: 100**

**This memorandum consists of 7 pages.**

Copyright reserved

| | ANSWERS | |
|---|---|---|
| 1 | 1VG2014 | 1 |
| 2 | INCLUDE A SOAK PIT | 1 |
| 3 | 1 : 300 | 1 |
| 4 | 2 | 1 |
| 5 | BRICK PAVING | 1 |
| 6 | DWELLING | 1 |
| 7 | BLACK | 1 |
| 8 | GREEN | 1 |
| 9 | 2000 / 2 m | 1 |
| 10 | WIRE FENCE | 1 |
| 11 | CORNER HEIGHT/HEIGHT ABOVE SEA LEVEL | 1 |
| 12 | BUILDING LINE | 1 |
| 13 | ELECTRICAL METER | 1 |
| 14 | NORTH POINT | 1 |
| 15 | NORTH-WEST | 2 |
| 16 | 8,378 | 2 |
| 17 | 37,8 | 2 |
| 18 | 44 m [calculation 1, answer 1, converted to metres 1] | 3 |
| 19 | 789,7 m² [calculation 1, answer 1, metres² 1] | 3 |
| 20 | *(See below)* | 4 |

TOTAL: 30

ANSWER 18
Show ALL calculations.

15+3.5+3.1+8.8+3.5+3.1+3.5 = 44 m

ANSWER 19
Show ALL calculations.

37,8 - (5+3 ) = 29,8
30 - (0,5+3) = 26,5
29,8 x 26,5 = 789,7 m²

20

FREEHAND 1

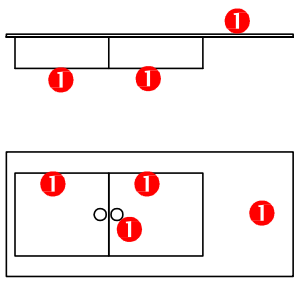

PAPER 1 QUESTION 1
GRADE 12
Feb.-Mar. 2015
MEMORANDUM

(2) MARK ALLOCATION
FOR TRUE LENGTH
CONSTRUCTION:
4 LINES x 2 = 8

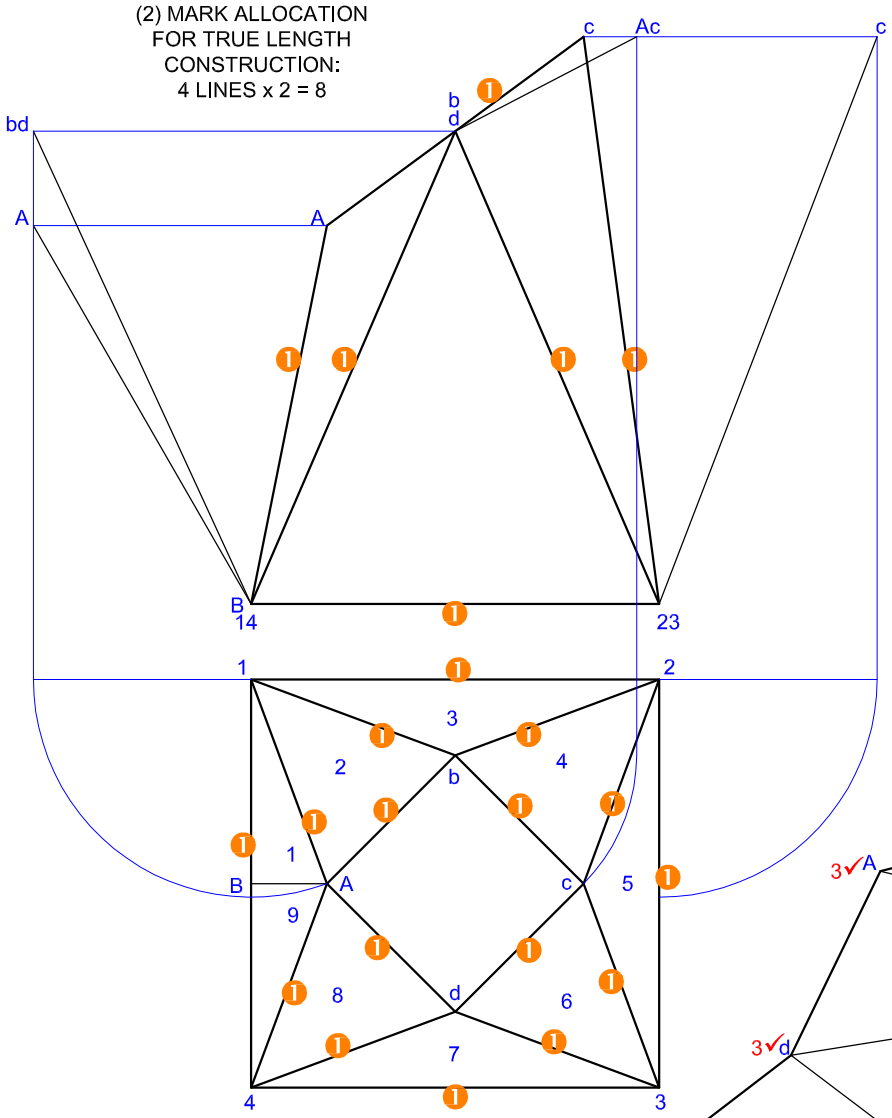


SEAM AB 3✓✓

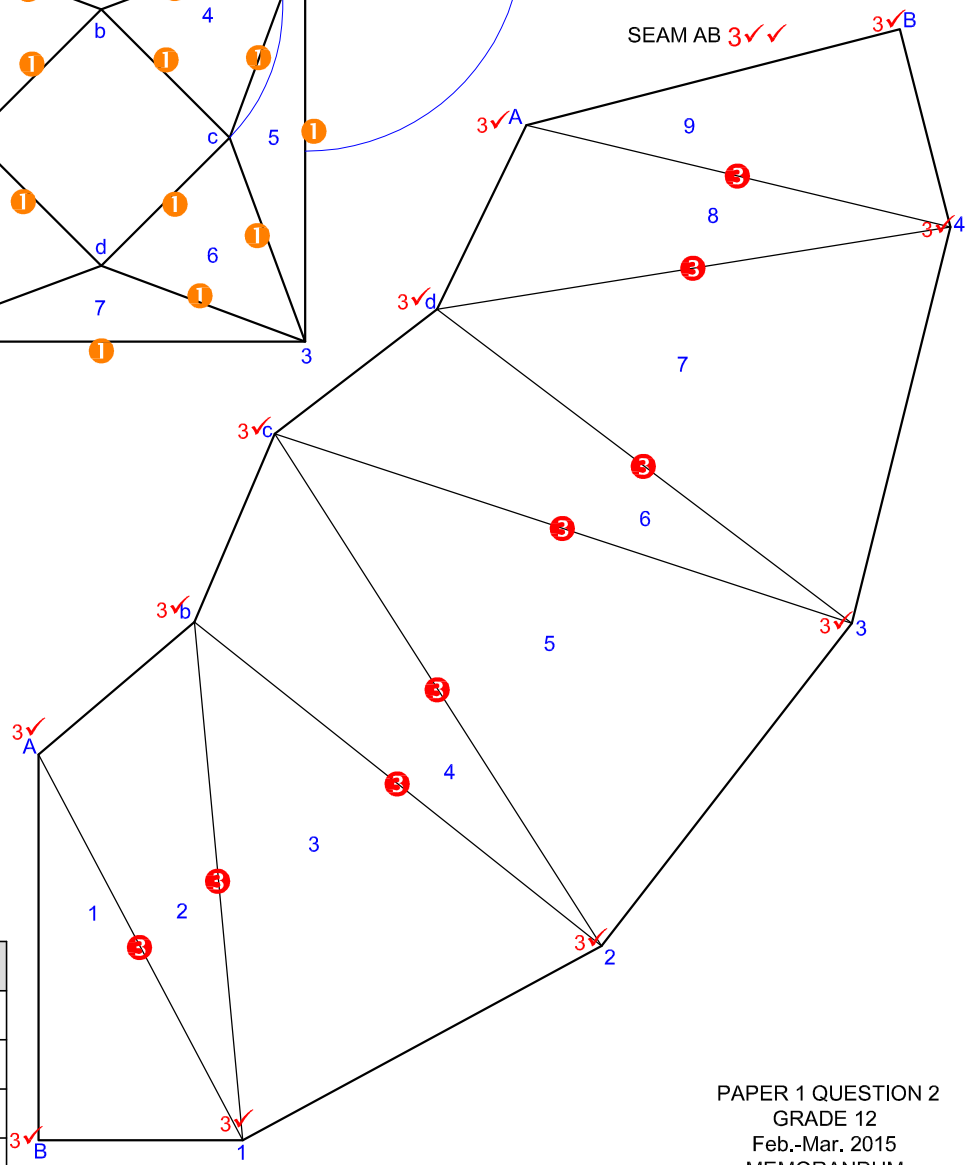


| ASSESSMENT CRITERIA | | |
|---|---|---|
| 1 | FRONT AND TOP VIEW | 11 |
| 2 | TL CONSTRUCTION | 8 |
| 3 | DEVELOPMENT | 17 |
| | **TOTAL** | **36** |

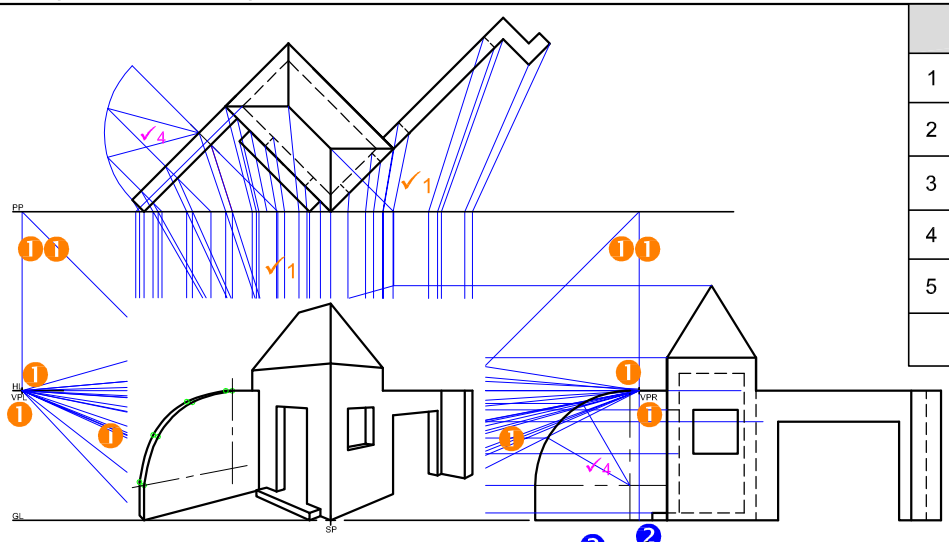

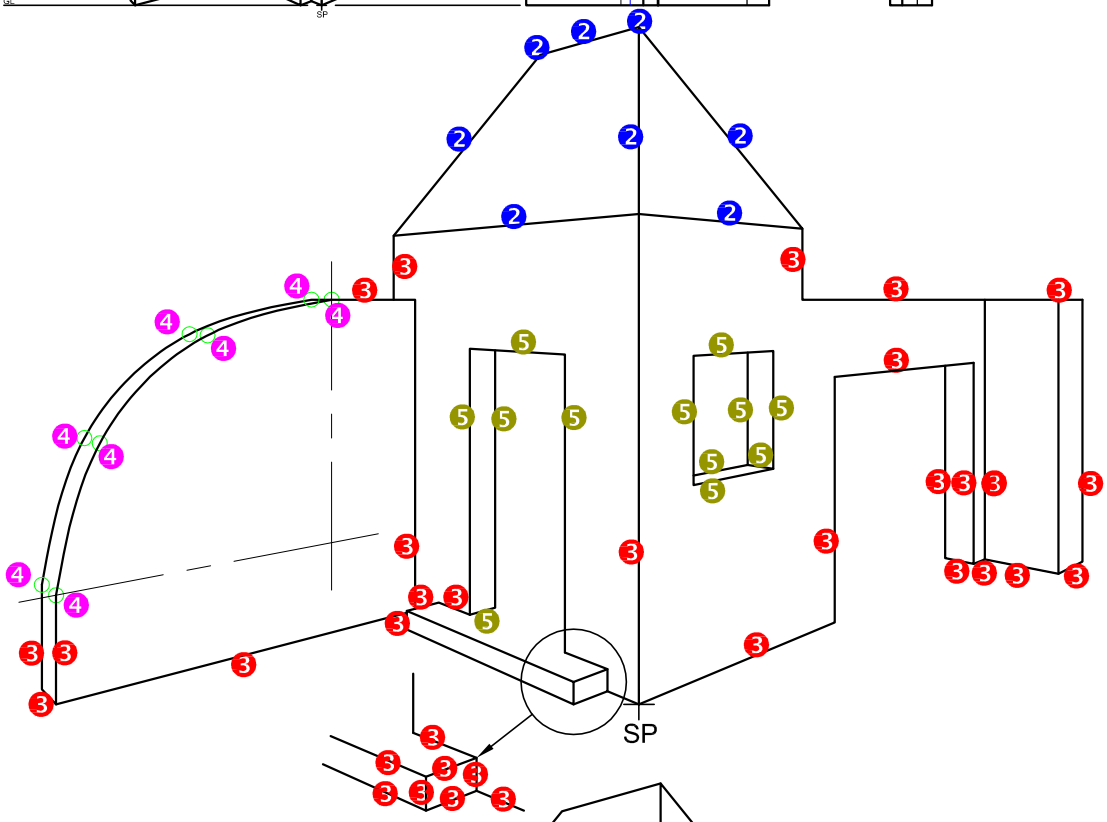

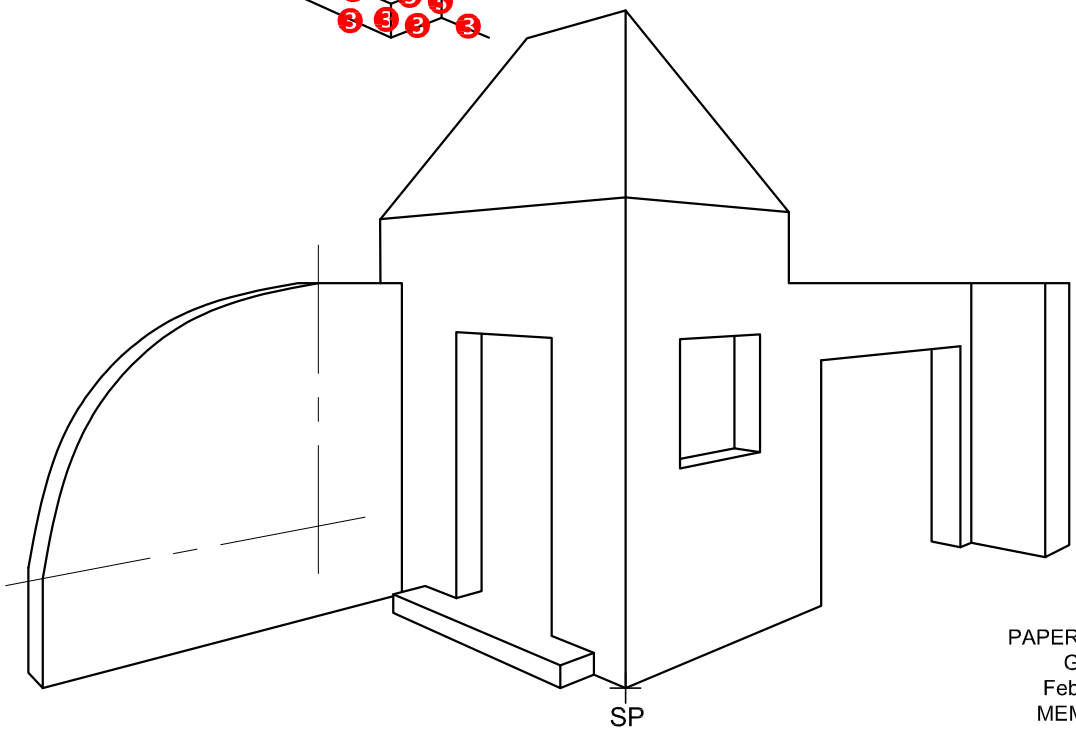

PAPER 1 QUESTION 2
GRADE 12
Feb.-Mar. 2015
MEMORANDUM

| ASSESSMENT CRITERIA | | |
|---|---|---|
| 1 | CONSTRUCTION + VPs | 7 |
| 2 | ROOF | 4 |
| 3 | WALLS | 17 |
| 4 | QUARTER-CIRCLE | 6 |
| 5 | WINDOW + DOOR | 6 |
| TOTAL | | 40 |

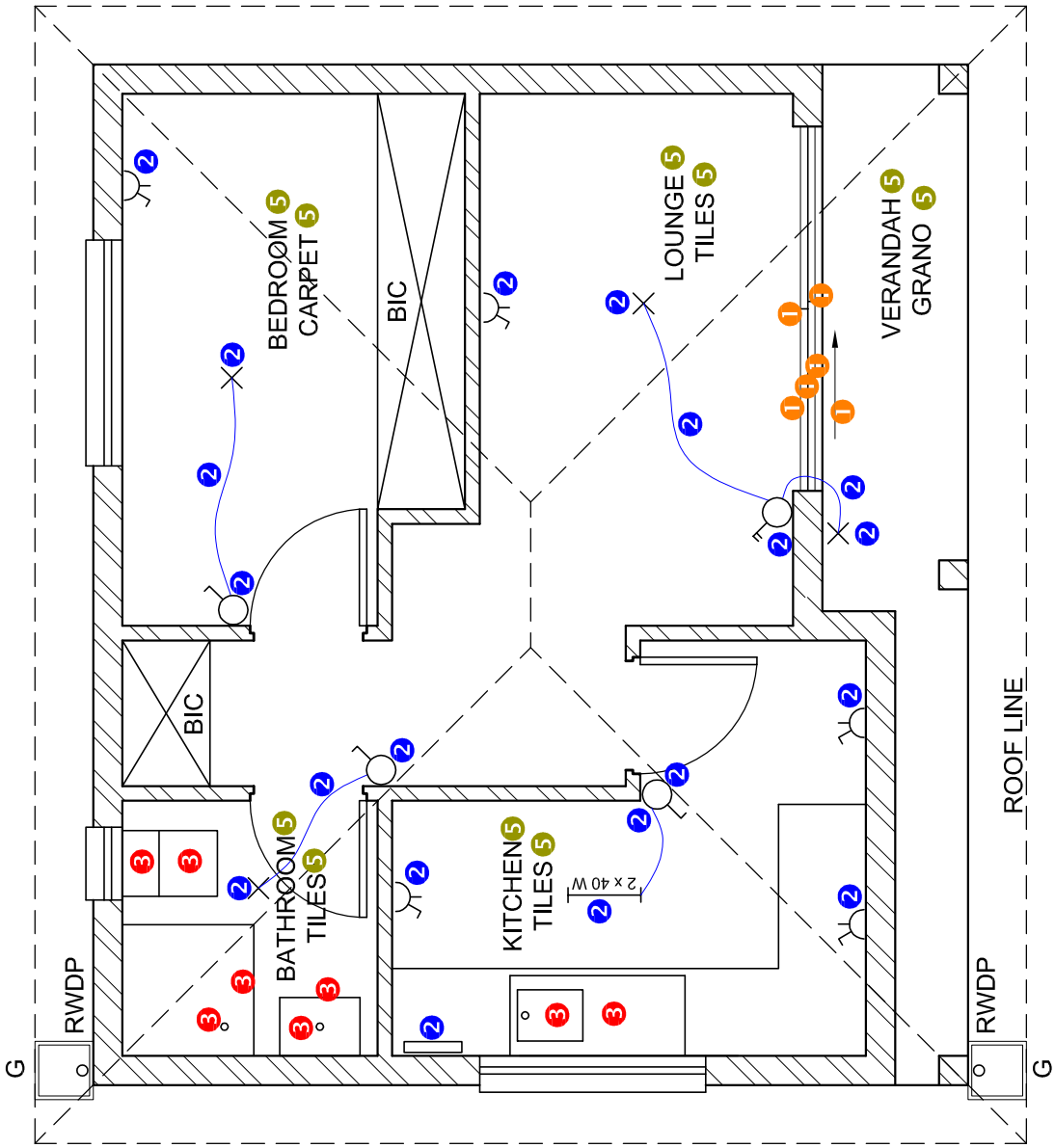

PAPER 1 QUESTION 3
GRADE 12
Feb.-Mar. 2015
MEMORANDUM

Copyright reserved

| ASSESSMENT CRITERIA | | POSSIBLE |
|---|---|---|
| FLOOR PLAN | | |
| 1 | DOORS + WINDOWS | 12 |
| 2 | ELECTRICAL | 10 |
| 3 | FIXTURES | 4 |
| 4 | HATCHING | 4 |
| 5 | LABELS | 5 |
| | SUBTOTAL | 35 |

FLOOR PLAN
SCALE 1 : 50

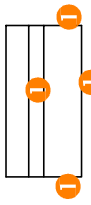

DETAIL OF MARK ALLOCATION FOR A WINDOW (2 x 3 windows = 6)

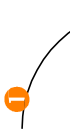

DETAIL OF MARK ALLOCATION FOR A DOOR (1 x 3 doors = 3)

**4 HATCHING ALLOCATION**

| | |
|---|---|
| SANS COMPLIANT (TYPE) | 2 |
| HATCHING CORRECTLY APPLIED | 2 |
| TOTAL | 4 |

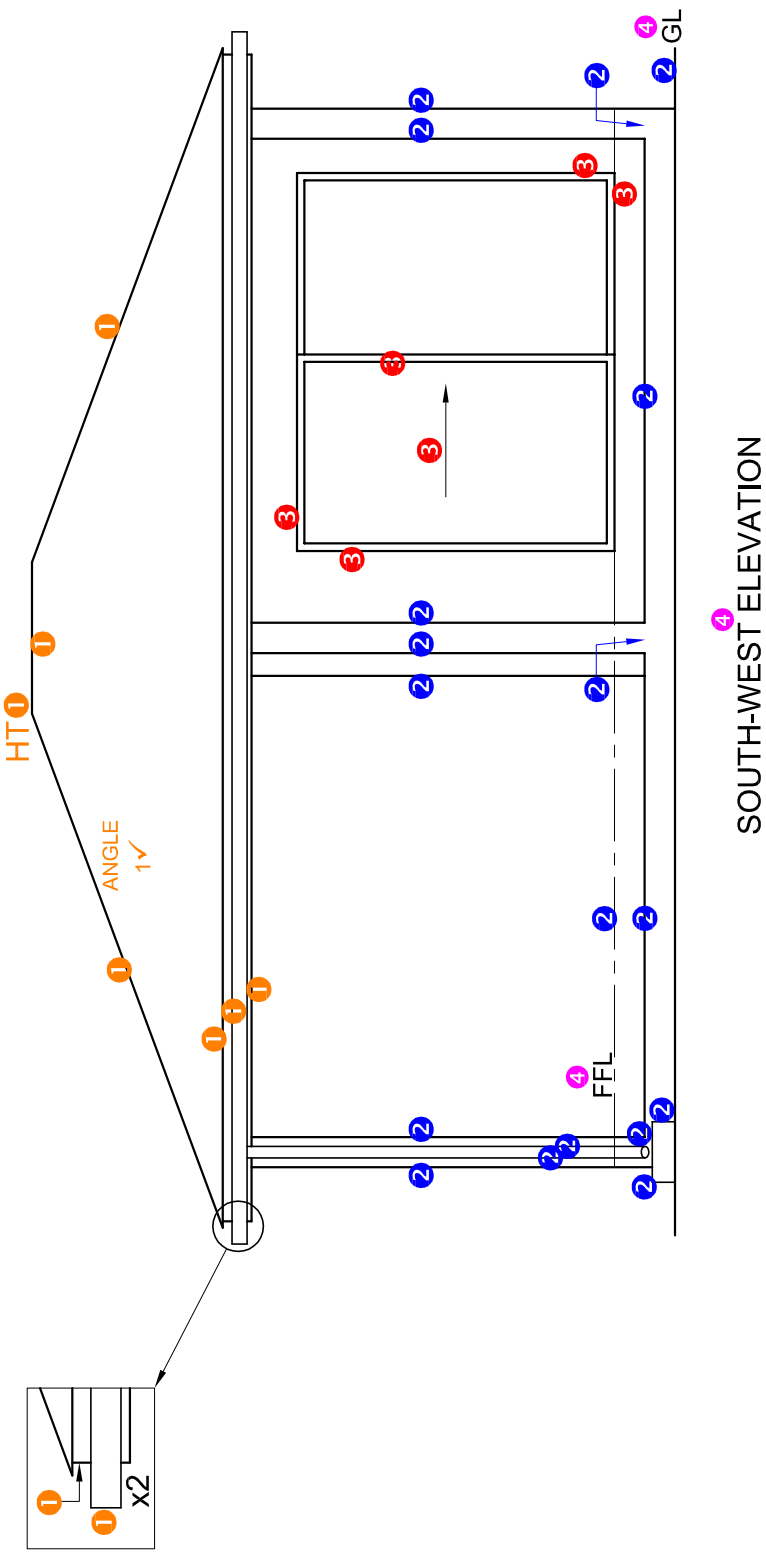

PAPER 1 QUESTION 4
GRADE 12
Feb.-Mar. 2015
MEMORANDUM

| ASSESSMENT CRITERIA | SOUTH-WEST ELEVATION | |
|---|---|---|
| 1 | ROOF | 6½ |
| 2 | WALLS + RWDP + FFL + GULLY | 9 |
| 3 | DOOR | 3 |
| 4 | LABELS | 1½ |
| | SUBTOTAL | 20 |

PAPER 1 QUESTION 4
GRADE 12
Feb.-Mar. 2015
MEMORANDUM

**MARK ALLOCATION FOR ROOF (1)**

| | |
|---|---|
| ROOF ANGLE | 1 |
| ROOF SHEET | 1 |
| PURLIN | 2 |
| PURLIN SPACING | 1 |
| TRUSS | 2 |
| TIMBER BEAM | 1 |
| FASCIA BOARD | 1 |
| BRANDERING | 2 |
| CEILING BOARD | 1 |
| TOTAL | 12 |

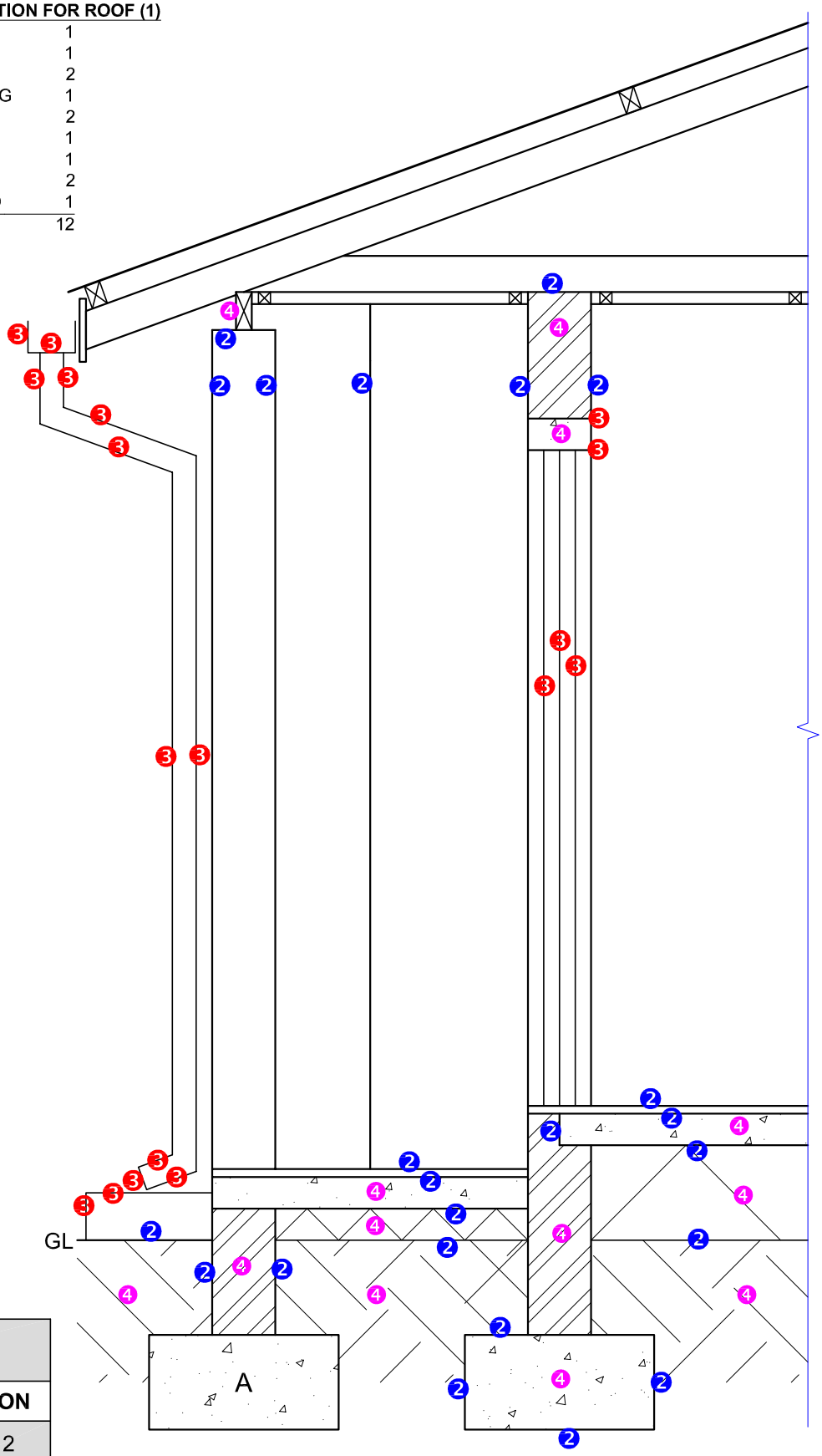


DETAILED SECTION
SCALE 1 : 20

| ASSESSMENT CRITERIA | | |
|---|---|---|
| DETAILED SECTION | | |
| 1 | ROOF DETAIL | 12 |
| 2 | FOUNDATIONS + WALLS + SLAB | 11½ |
| 3 | DOOR + GULLY RWDP + GUTTER | 9 |
| 4 | HATCHING | 6½ |
| SUBTOTAL | | 39 |

PAPER 1 QUESTION 4
GRADE 12
Feb.-Mar. 2015
MEMORANDUM

Copyright reserved