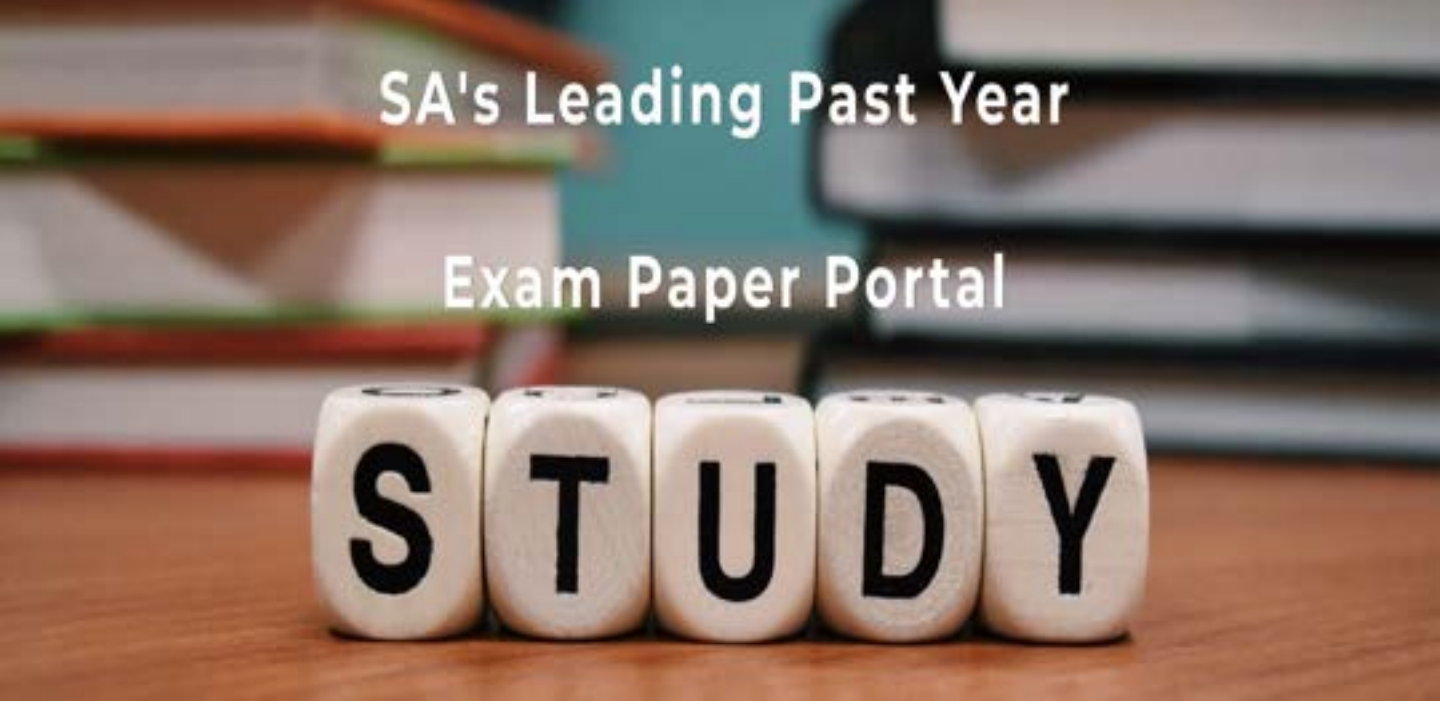

You have Downloaded, yet Another Great Resource to assist you with your Studies ☺

Thank You for Supporting SA Exam Papers

Your Leading Past Year Exam Paper Resource Portal

Visit us @ www.saexampapers.co.za

SA EXAM PAPERS

basic education

Department:
Basic Education
REPUBLIC OF SOUTH AFRICA

NATIONAL SENIOR CERTIFICATE

GRADE 12

ENGINEERING GRAPHICS AND DESIGN P1

FEBRUARY/MARCH 2016

MEMORANDUM

MARKS: 100

This memorandum consists of 7 pages.

Copyright reserved

	ANSWERS	
1	2	1
2	031 5836092	1
3	REPLACE FUEL TANKS	1
4	5 500	1
5	IBR	1
6	4	1
7	3	1
8	DEMOLISH/REMOVE	1
9	RAMP	1
10	BLUE	1
11	NO COLOUR	1
12	GULLEY	1
13	ADJACENT BUILDING/STRUCTURE	1
14	EAST	2
15	SPEED UP DRAWING PROCESS/ STANDARDISATION OF PRESENTATION	2
16	SCALE	1
17	271,3 m	2
18	82,28 m [calculation 1, answer 1, converted to metres 1]	3
19	318,2179 m² [calculation 1, answer 1, metres² 1]	3
20	*See below*	4

TOTAL: 30

ANSWER 18
Show ALL calculations.

20,57 + 6,545 + 7,48 + 6,545 + 28,05 + 13,09 = 82,28 m

ANSWER 19
Show ALL calculations.

(20,57 x 13,09) + (6,545 x 7,48)
269,2613 + 48,9566
318,2179 m²

20

FREEHAND 1

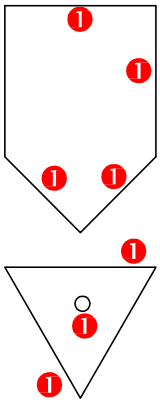

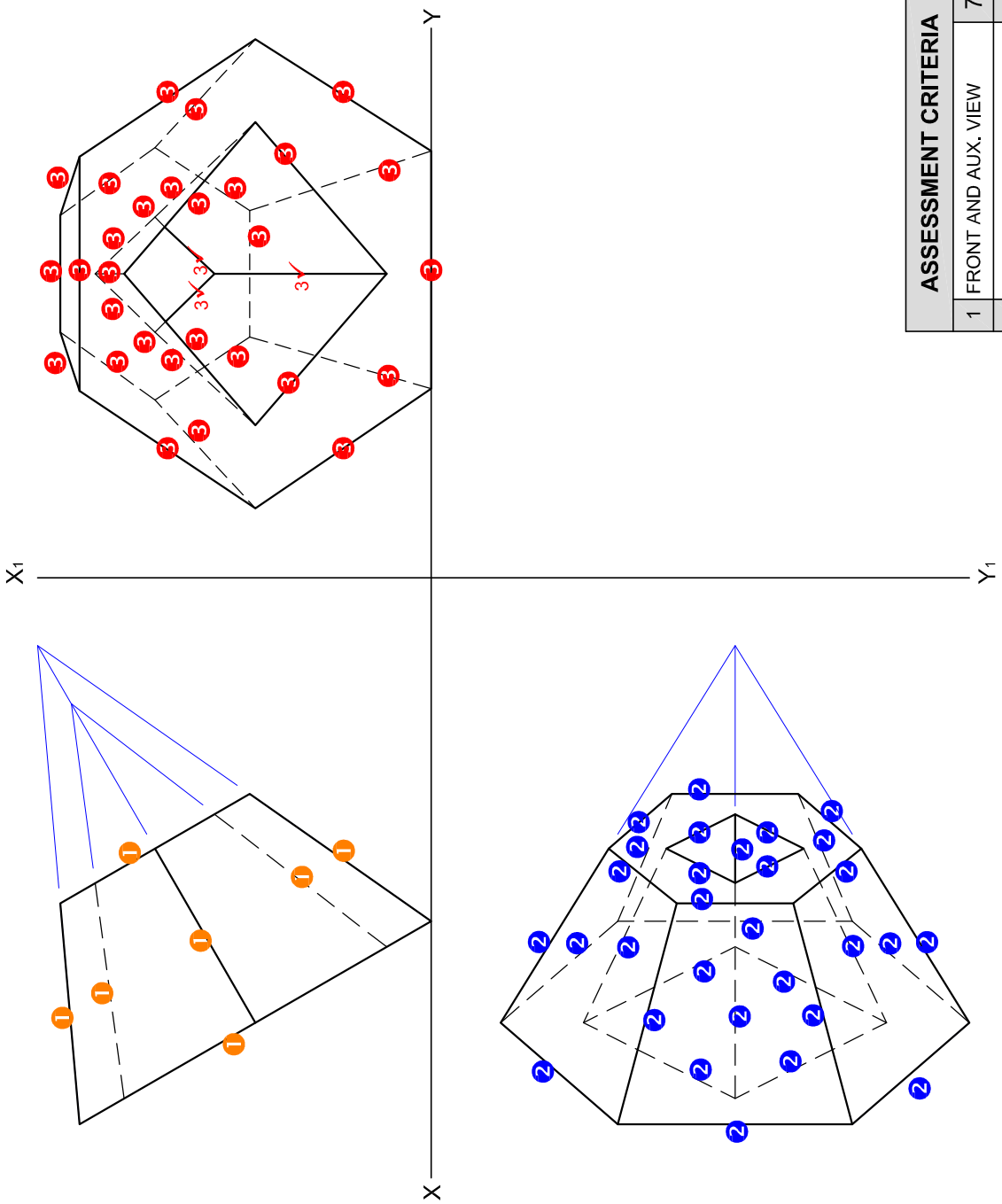

PAPER 1 QUESTION 1
GRADE 12
Feb.-Mar.
MEMORANDUM

ASSESSMENT CRITERIA		
1	FRONT AND AUX. VIEW	$7\frac{1}{2}$
2	TOP VIEW	15
3	LEFT VIEW	$17\frac{1}{2}$
	TOTAL	40

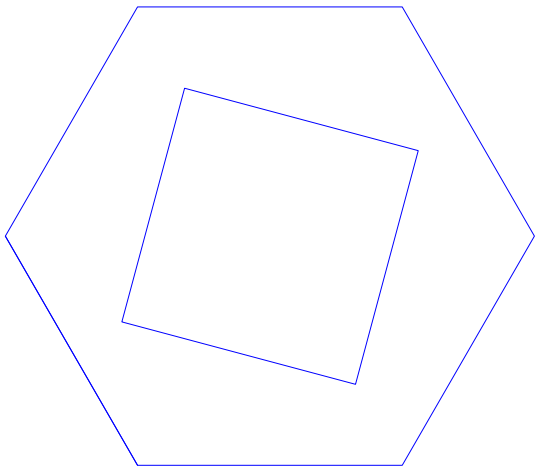

ANY ACCEPTABLE CONSTRUCTION METHOD USED FOR THE AUXILIARY VIEW

1✓✓✓✓

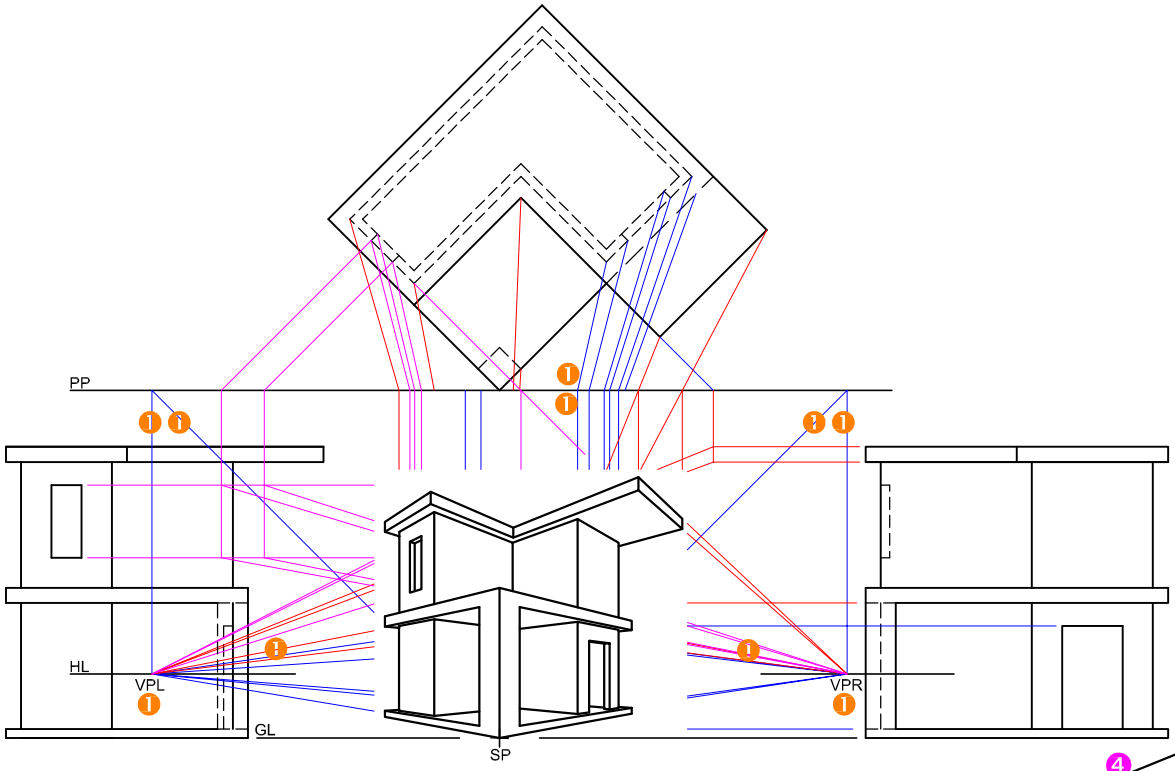

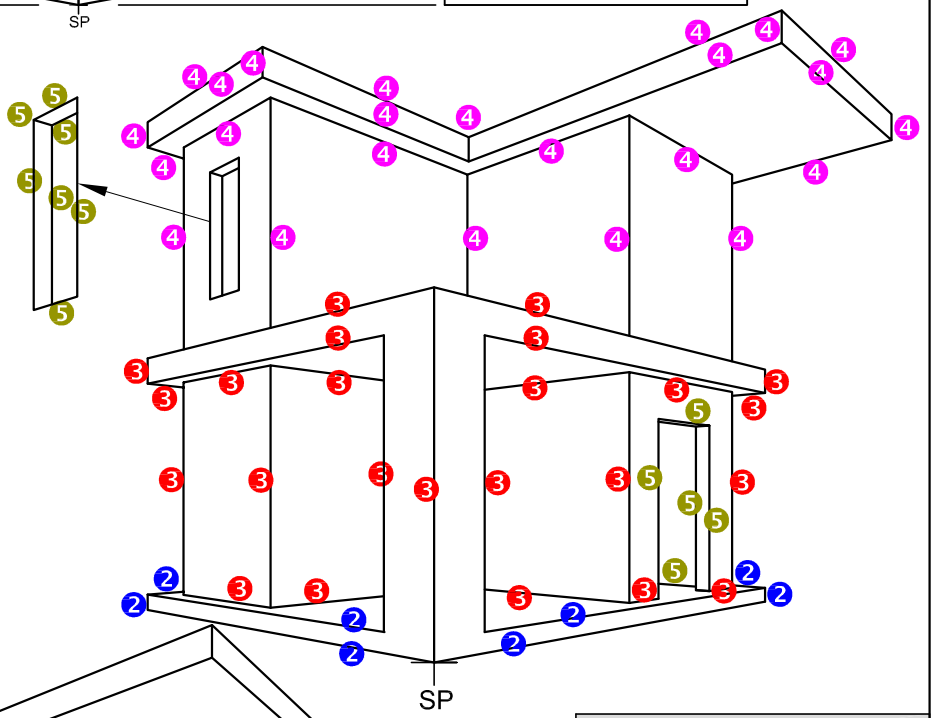

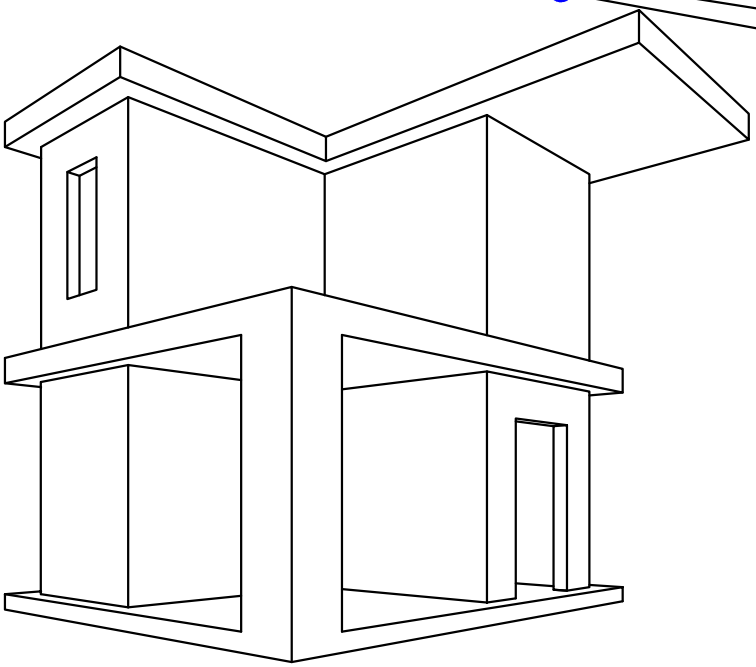

PAPER 1 QUESTION 2
GRADE 12
Feb.-Mar.2016
MEMORANDUM

ASSESSMENT CRITERIA		
1	CONSTRUCTION + VPs	5
2	FLOOR	4
3	GROUND FLOOR	12
4	FIRST FLOOR	12
5	WINDOW + DOOR	6
	TOTAL	**39**

PAPER 1 QUESTION 3
GRADE 12
Feb.-Mar.2016
MEMORANDUM

Copyright reserved

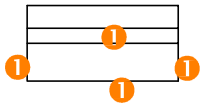

DETAIL OF MARK ALLOCATION FOR A WINDOW (2 x 4 windows = 8)

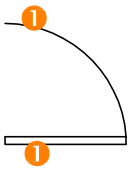

DETAIL OF MARK ALLOCATION FOR A DOOR (1 x 2 doors = 2)

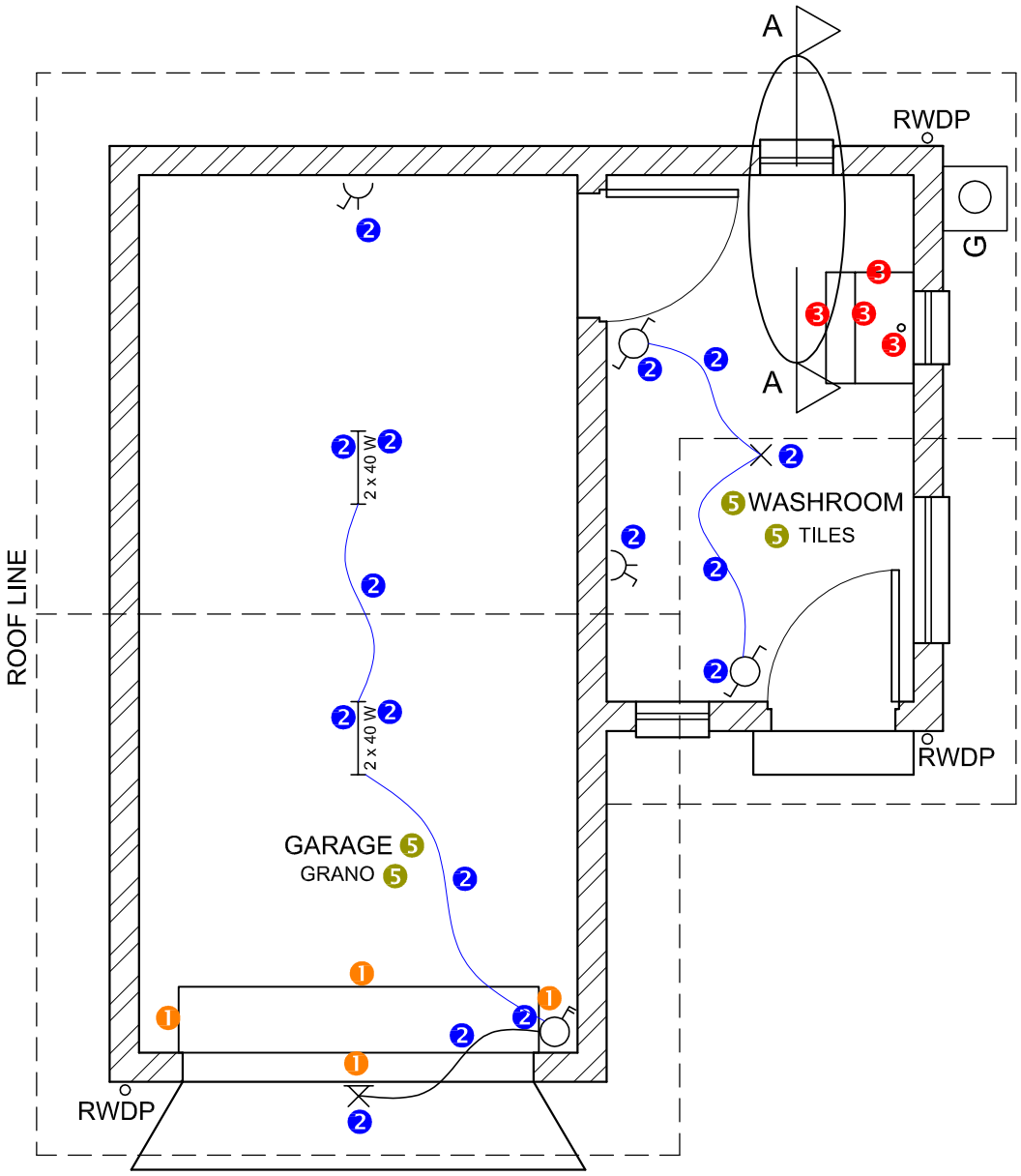

FLOOR PLAN
SCALE 1 : 50

ASSESSMENT CRITERIA		
FLOOR PLAN		
1	DOORS + WINDOWS	12
2	ELECTRICAL	8
3	FIXTURES	2
4	HATCHING	4
5	LABELS	2
SUBTOTAL		28

4 HATCHING ALLOCATION

SANS COMPLIANT (TYPE)	2
HATCHING CORRECTLY APPLIED	2
TOTAL	4

PAPER 1 QUESTION 4
GRADE 12
Feb.-Mar.2016
MEMORANDUM

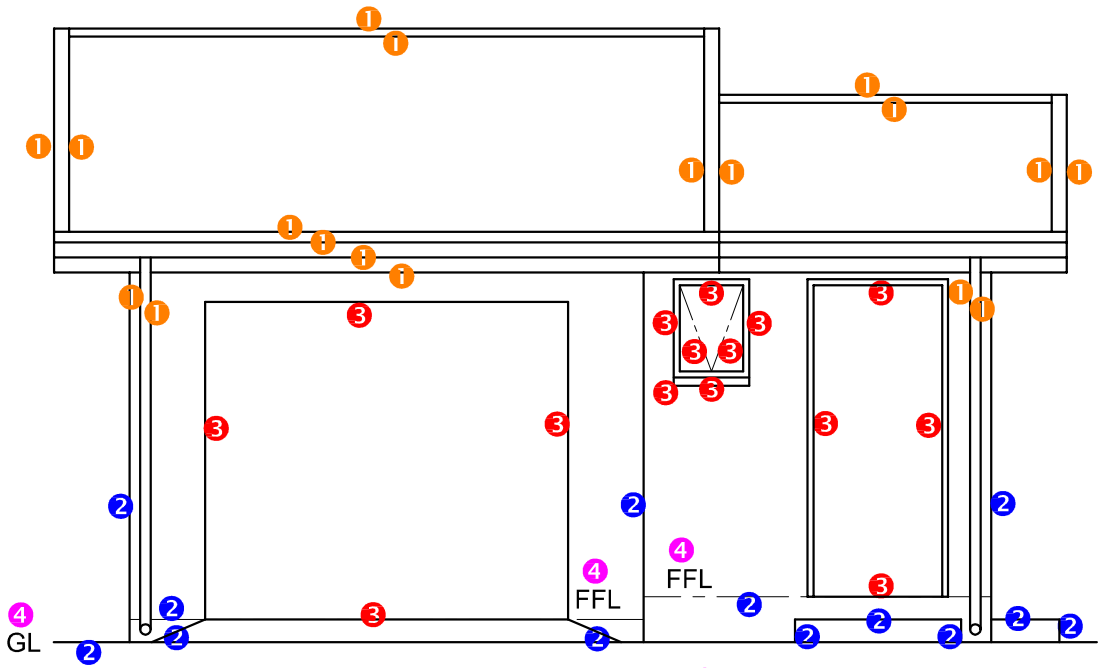

SOUTH EAST ELEVATION 4

ASSESSMENT CRITERIA		
SOUTH EAST ELEVATION		
1	ROOF + RWDP	9
2	WALLS + FFL + GULLEY + STEP + RAMP	$6\frac{1}{2}$
3	DOOR + WINDOW	$7\frac{1}{2}$
4	LABELS	2
SUBTOTAL		**25**

PAPER 1 QUESTION 4
GRADE 12
Feb.-Mar.2016
MEMORANDUM

1. MARK ALLOCATION FOR ROOF

A: ROOF ANGLE	1
B: ROOF SHEET	1
C: PURLINS	1
D: PURLIN SPACING	1
E: TRUSS	2
F: FASCIA BOARD	1
G: BARGE BOARD	1
H: WALL PLATE	1
I: BRANDERING	1
J: CEILING BOARD	1
K: RWDP	4
L: GUTTER	1
TOTAL	16

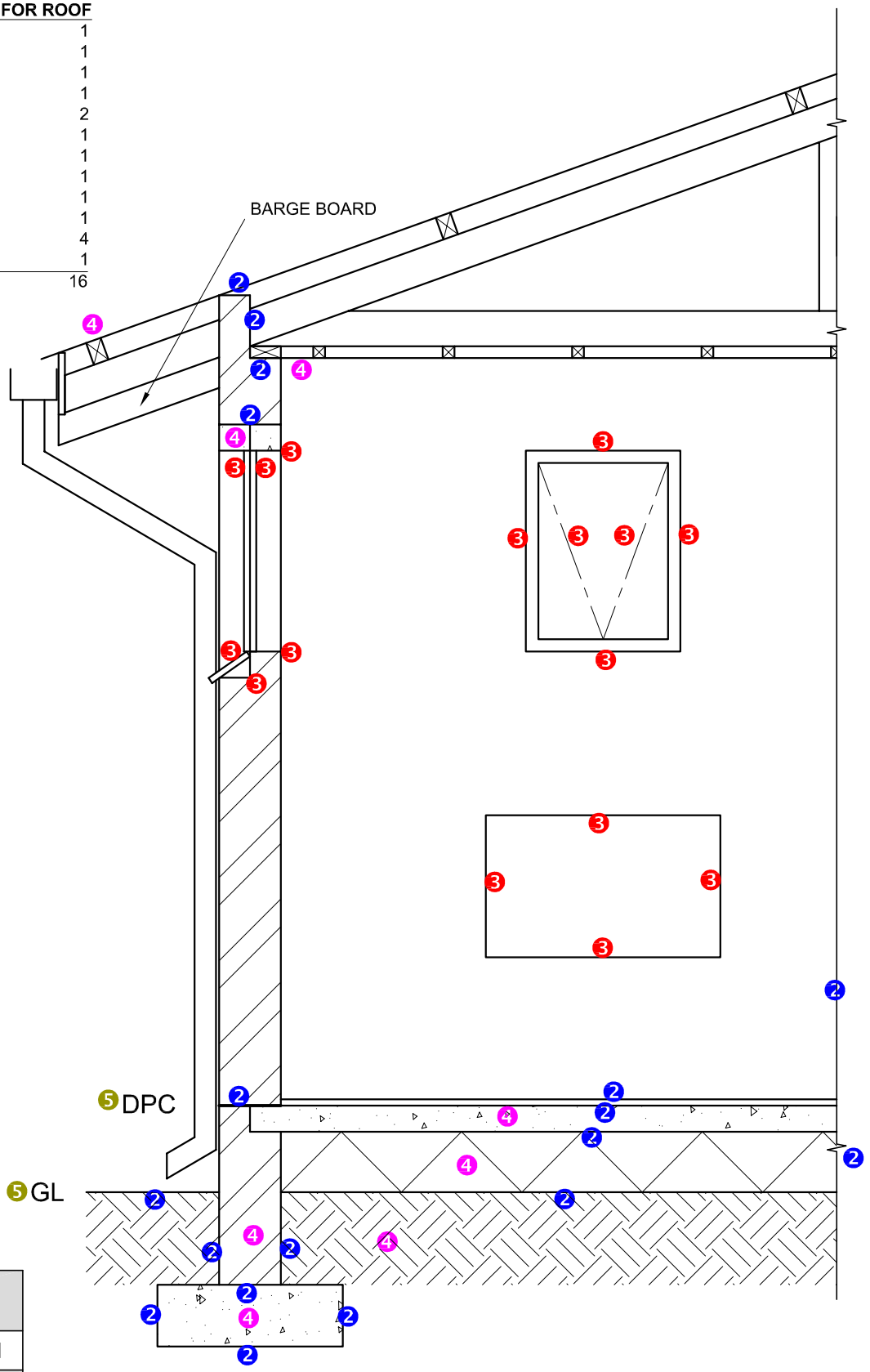

ASSESSMENT CRITERIA		
DETAILED SECTION		
1	ROOF DETAIL + RWDP	16
2	FOUNDATION + WALL + LINE BREAK	9
3	WINDOW + WASHTUB	8
4	HATCHING	4
5	LABELS	1
SUBTOTAL		**38**

DETAILED SECTION ON A-A
SCALE 1 : 20

PAPER 1 QUESTION 4
GRADE 12
Feb.-Mar.2016
MEMORANDUM