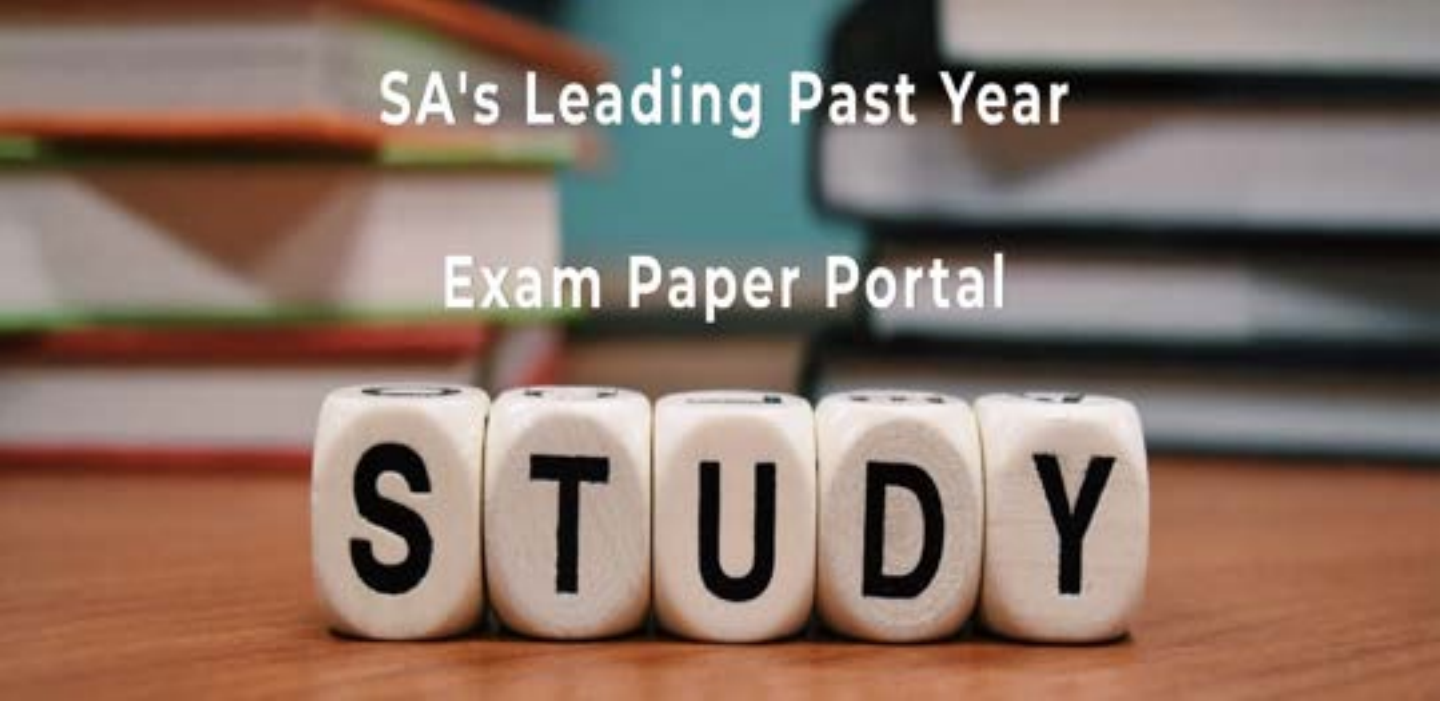

You have Downloaded, yet Another Great Resource to assist you with your Studies ☺

Thank You for Supporting SA Exam Papers

Your Leading Past Year Exam Paper Resource Portal

Visit us @ www.saexampapers.co.za

SA EXAM PAPERS

basic education

Department:
Basic Education
REPUBLIC OF SOUTH AFRICA

NATIONAL SENIOR CERTIFICATE

GRADE 12

ENGINEERING GRAPHICS AND DESIGN P1

NOVEMBER 2015

MEMORANDUM

MARKS: 100

This memorandum consists of 7 pages.

Copyright reserved

	ANSWERS	
1	AFSP-2015	1
2	2	1
3	1	1
4	MRS SCHUTTE	1
5	2015-02-13	1
6	2	1
7	INSPECTION CHAMBER	1
8	DIRECTION OF FLOW	1
9	TREE	1
10	RED	1
11	CONTOUR LINE	1
12	DEMOLISH/REMOVE	1
13	30,25 m	1
14	4 700 mm	1
15	3 m	2
16	SOUTH-WEST	2
17	ELECTRICAL SUBSTATION	2
18	72 m [calculation 1, answer 1, converted to metres 1]	3
19	248m² [calculation 1, answer 1, metres² 1]	3
20	*See below*	4

TOTAL 30

ANSWER 18
Show ALL calculations.

13 + 6 + 6 + 6 + 3 + 8 + 10 + 20 = 72 m

ANSWER 19
Show ALL calculations.

13 x 6	= 78
6 x 7	= 42
10 x 8	= 80
8 x 6	= 48
	248 m²

20

FREEHAND 1

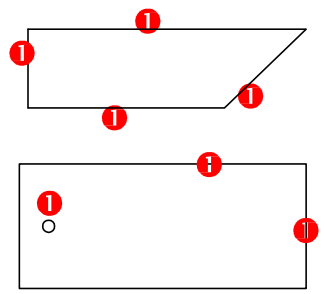

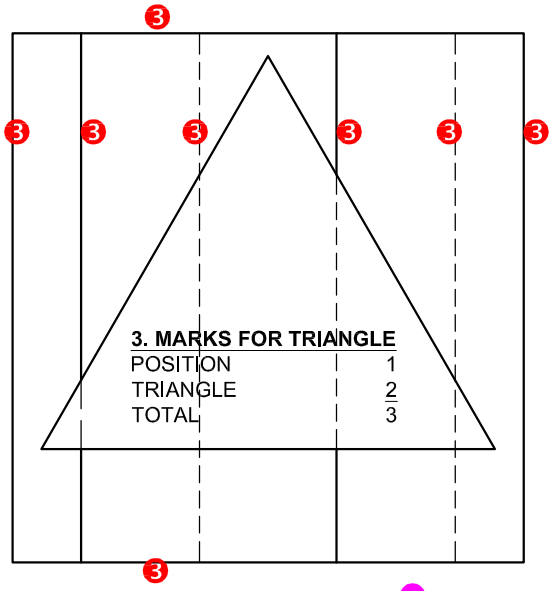

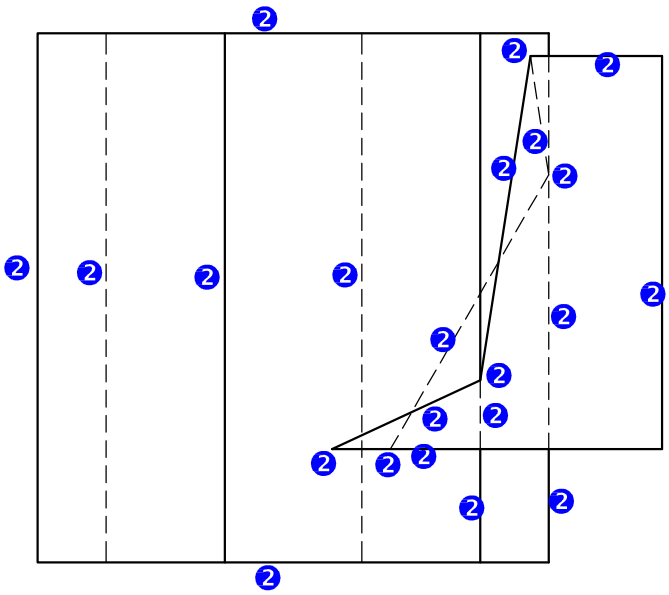

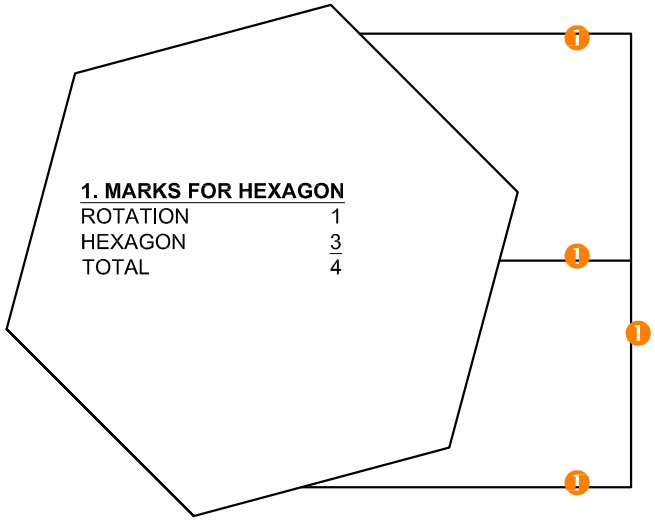

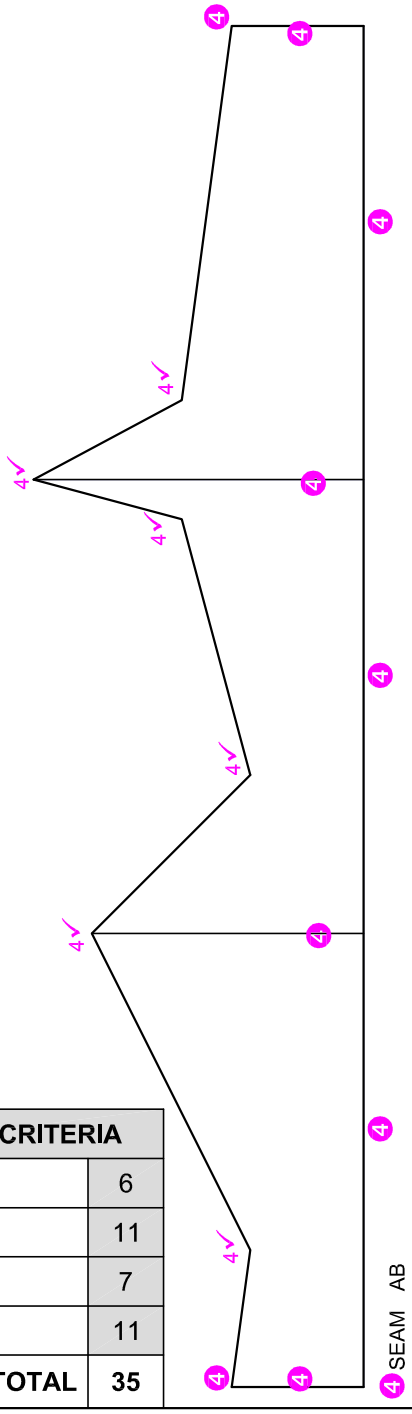

PAPER 1 QUESTION 1
GRADE 12
November 2015
MEMORANDUM

ASSESSMENT CRITERIA		
1	TOP VIEW	6
2	FRONT VIEW	11
3	RIGHT VIEW	7
4	DEVELOPMENT	11
	TOTAL	**35**

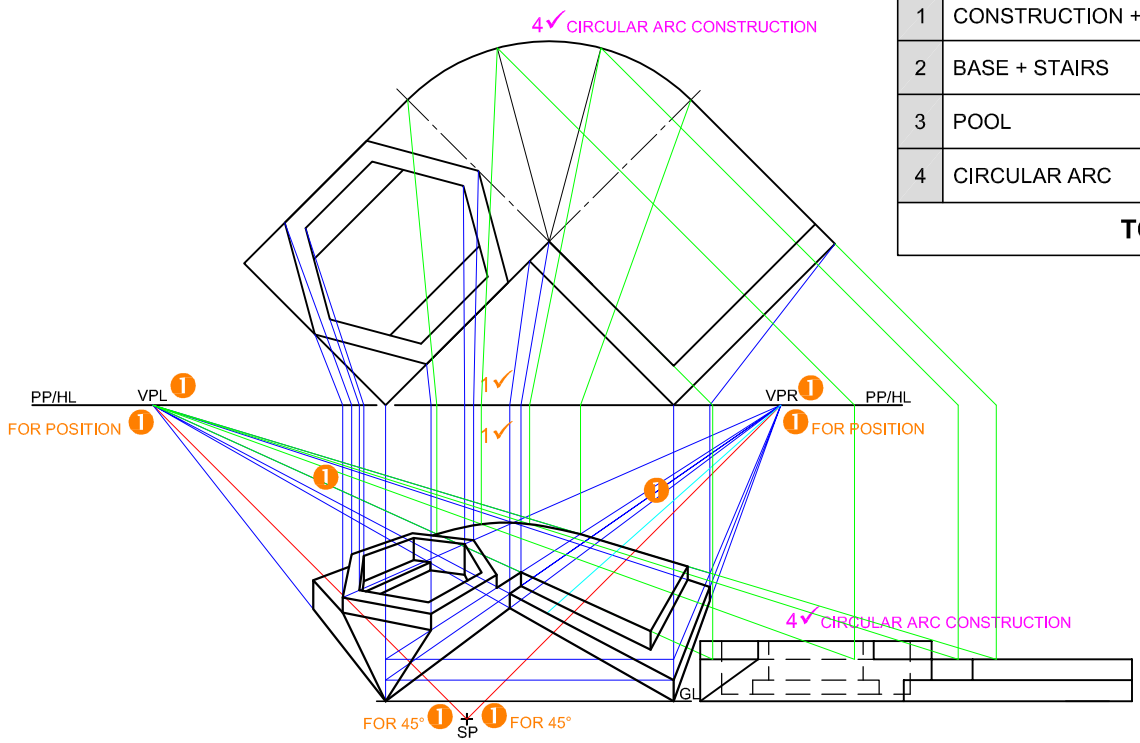

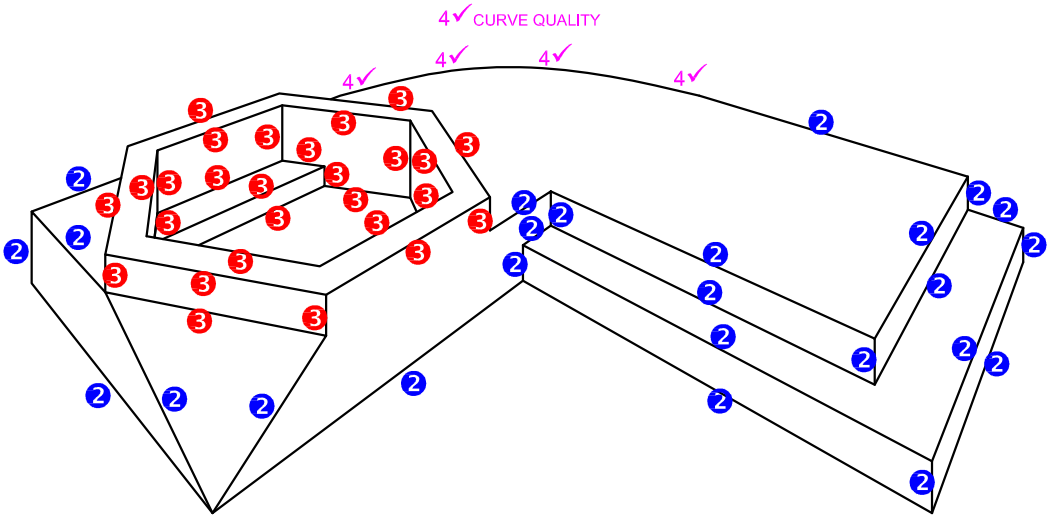

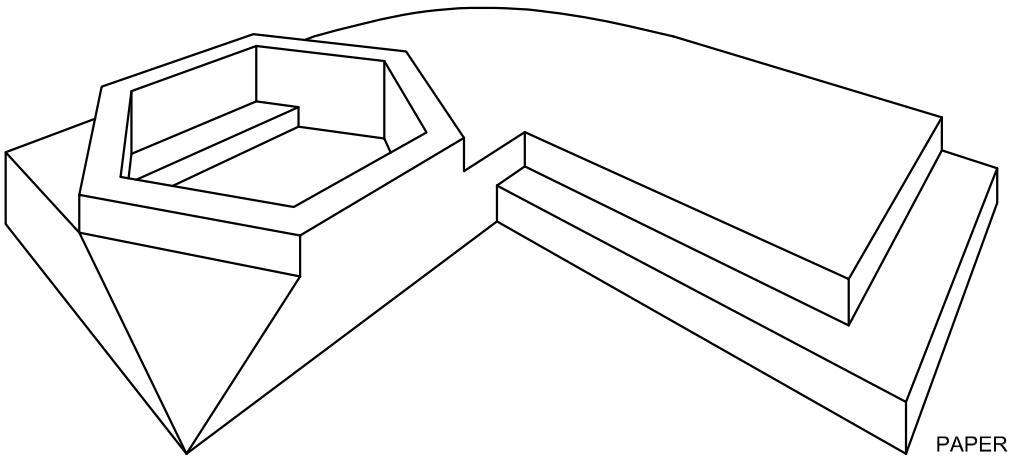

PAPER 1 QUESTION 2
GRADE 12
November 2015
MEMORANDUM

ASSESSMENT CRITERIA		
1	CONSTRUCTION + VPs	6
2	BASE + STAIRS	12½
3	POOL	13½
4	CIRCULAR ARC	7
	TOTAL	39

SP

PAPER 1 QUESTION 3
GRADE 12
November 2015
MEMORANDUM

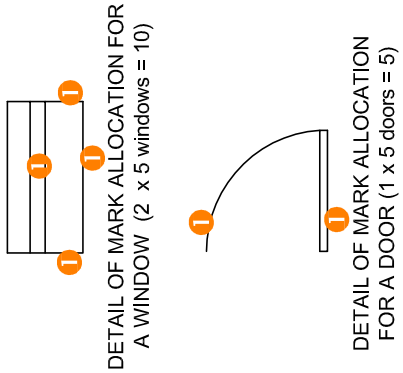

ASSESSMENT CRITERIA		POSSIBLE
FLOOR PLAN		
1	DOORS + WINDOWS	15
2	ELECTRICAL	9
3	FIXTURES	4
4	HATCHING	4
5	LABELS	5
	SUBTOTAL	37

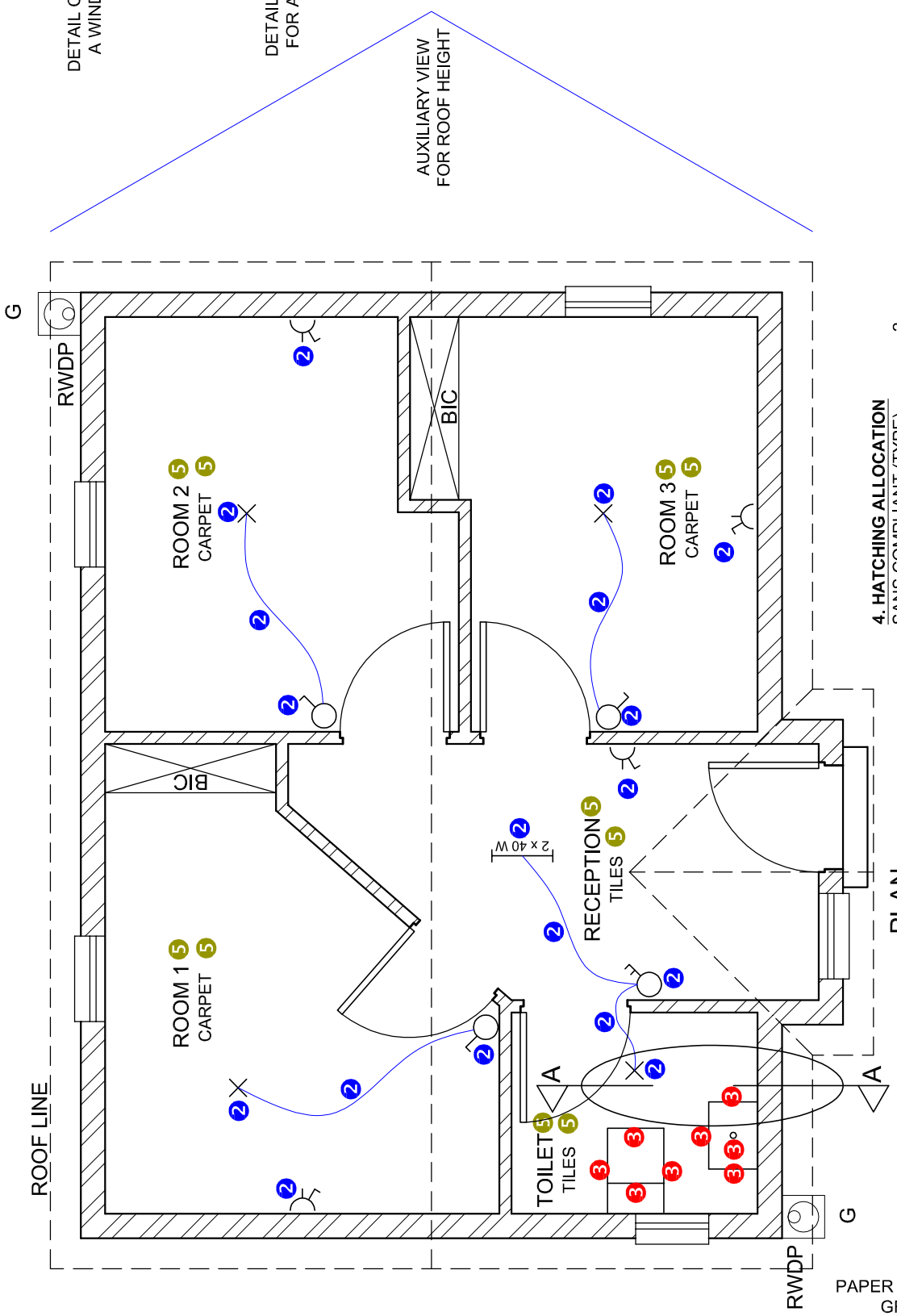

4. HATCHING ALLOCATION

SANS COMPLIANT (TYPE)	2
HATCHING CORRECTLY APPLIED	2
TOTAL	4

PAPER 1 QUESTION 4
GRADE 12
November 2015
MEMORANDUM

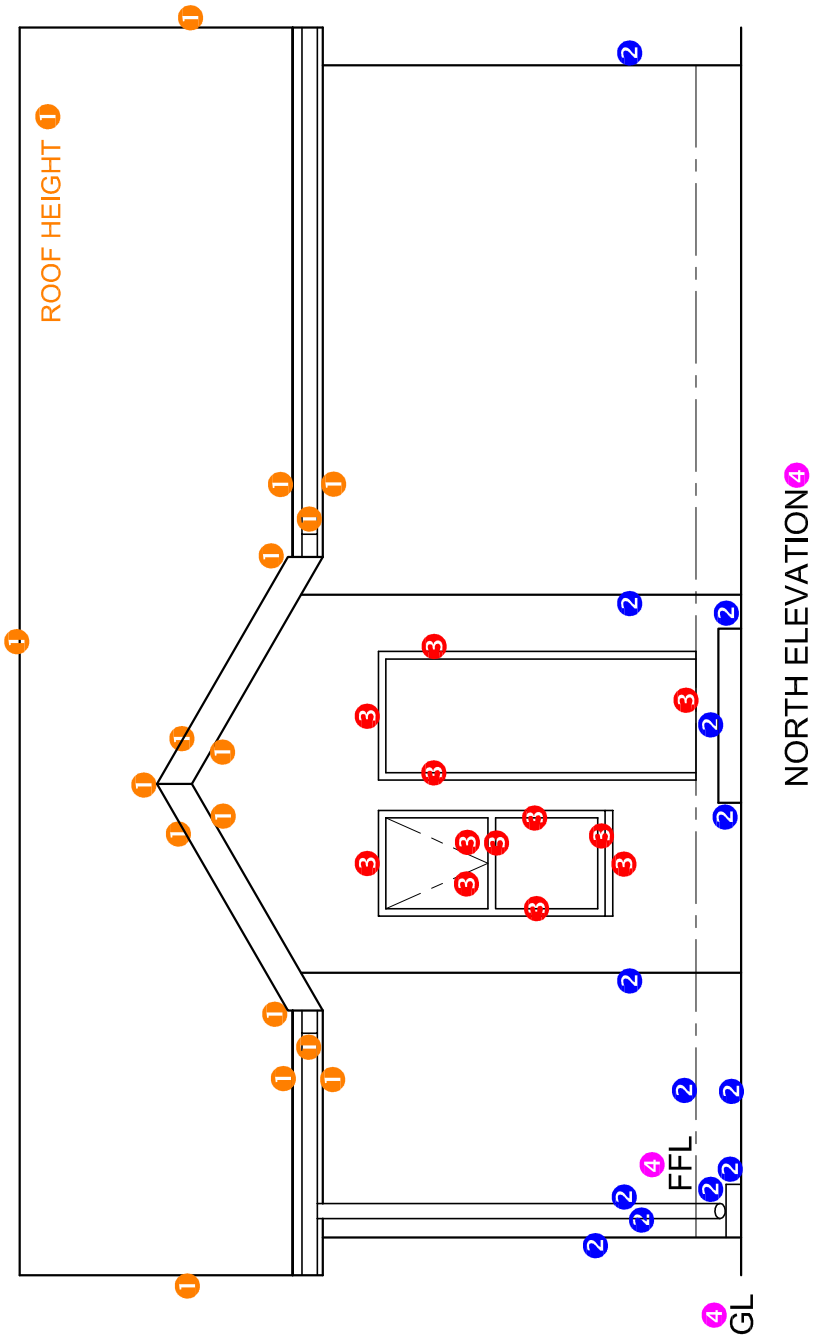

ASSESSMENT CRITERIA	NORTH ELEVATION	
1	ROOF	8½
2	WALLS + RWDP + FFL + GULLY	6½
3	DOOR + WINDOW	6
4	LABELS	1½
	SUBTOTAL	22½

PAPER 1 QUESTION 4
GRADE 12
November 2015
MEMORANDUM

1.

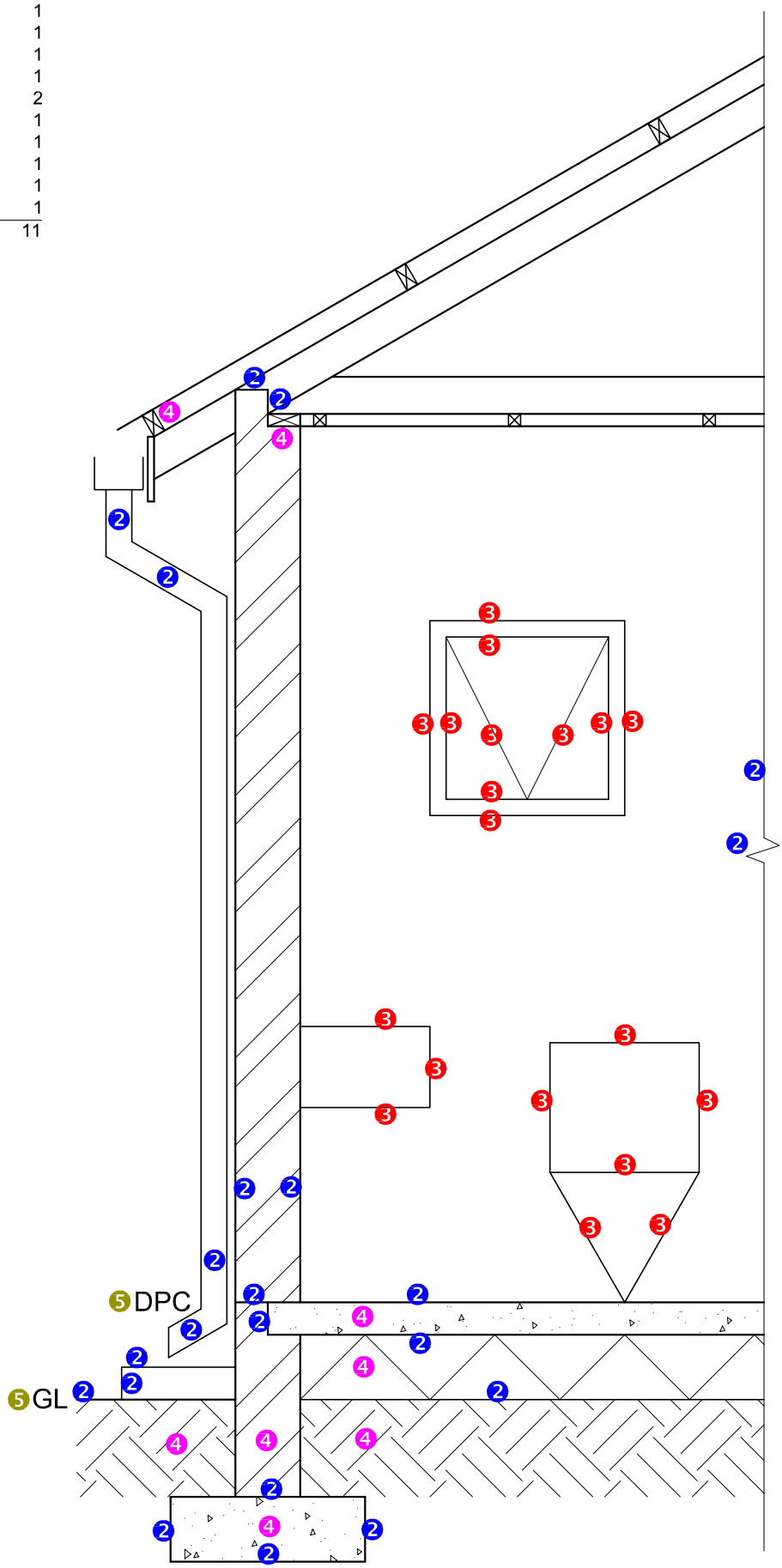

MARK ALLOCATION FOR ROOF

A: ROOF ANGLE	1
B: ROOF SHEET	1
C: PURLIN	1
D: PURLIN SPACING	1
E: TRUSS	2
F: FASCIA BOARD	1
G: WALL PLATE	1
H: BRANDERING	1
I: CEILING BOARD	1
J: GUTTER	1
TOTAL	11

ASSESSMENT CRITERIA		
DETAILED SECTION		
1	ROOF DETAIL	11
2	FOUNDATION + WALL + RWDP + GULLEY + LINE BREAK	11
3	WINDOW + WC + WB	9½
4	HATCHING	4
5	LABELS	1
SUBTOTAL		**36½**

DETAILED SECTION
SCALE 1 : 20

PAPER 1 QUESTION 4
GRADE 12
November 2015
MEMORANDUM

Copyright reserved