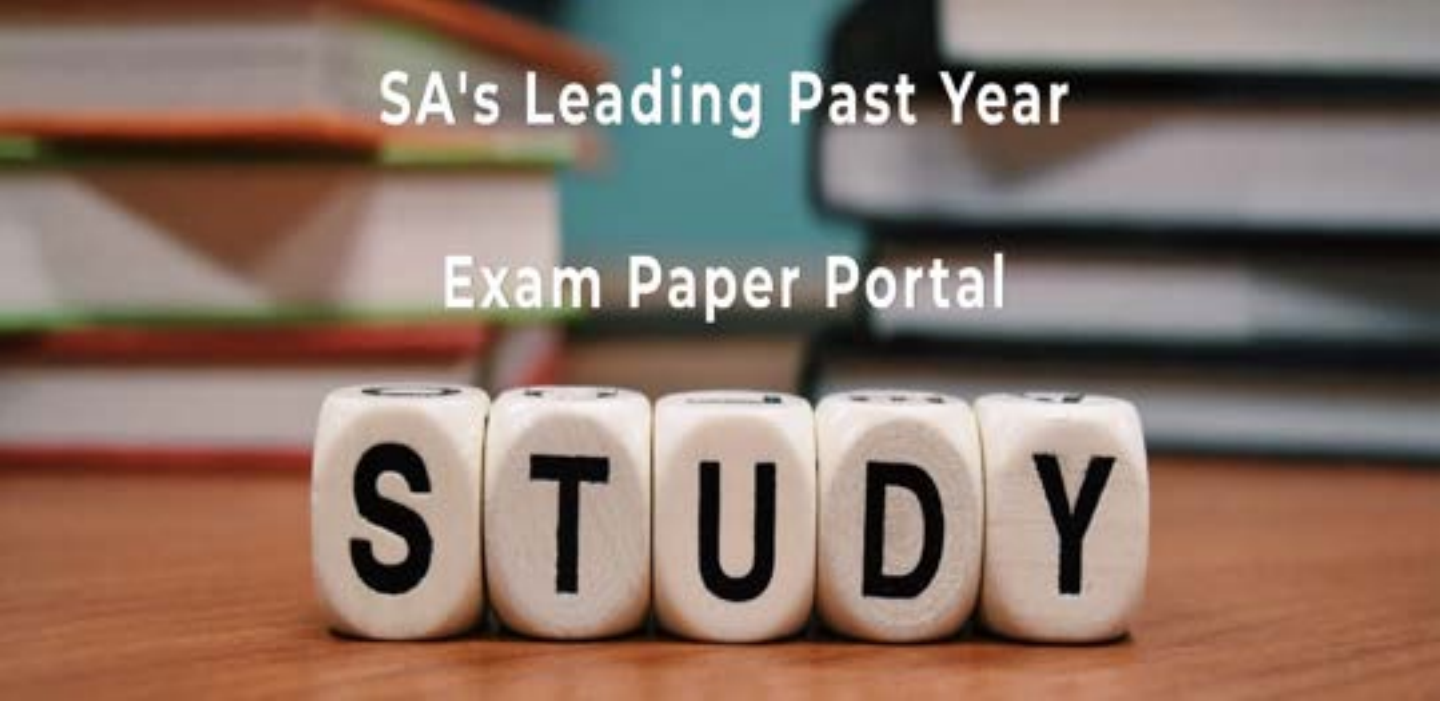

You have Downloaded, yet Another Great Resource to assist you with your Studies ☺

Thank You for Supporting SA Exam Papers

Your Leading Past Year Exam Paper Resource Portal

Visit us @ www.saexampapers.co.za

SA EXAM PAPERS

basic education

Department:
Basic Education
REPUBLIC OF SOUTH AFRICA

NATIONAL SENIOR CERTIFICATE

GRADE 12

ENGINEERING GRAPHICS AND DESIGN P1

FEBRUARY/MARCH 2011

MEMORANDUM

MARKS: 100

This memorandum consists of 5 pages.

Copyright reserved

STAPLE

ANSWERS		
1	THE OUTBUILDING IS OUTSIDE THE BUILDING LINE **OR** THE OUTBUILDING ROOF IS OVER THE BOUNDARY LINE.	2
2	79	1
3	1	1
4	SCALE 1 : 200	1
5	12-04-2010	1
6	KAYSERS BEACH	1
7	MARLIN DRIVE	1
8	2	1
9	14	1
10	INSPECTION EYE	1
11	MANHOLE	1
12	BUILDING LINE	1
13	MUNICIPAL SEWER LINE	1
14	CONTOUR LINE	1
15	ROOF OVERHANG	1
16	BOUNDARY LINE	1
17	ISLAND IN THE ROAD	1
18	0.5 m	1
19	SOUTH	1
20	37.806 + 24.200 + 10.615 + 30.300 + 31.706 ❶ = **134.627** ✓m✓	$2\frac{1}{2}$
21	37.806 x 31.706 = 1198.67704 ❶ 37.806 - 30.3 = 7.506 ❶ 7.506 x 7.506 = 56.340036 ❶ 56.340036 / 2 = 28.170018 ❶ 1198.67704 - 28.170018 ❶ = **1170.5** ✓**m²** ✓	$4\frac{1}{2}$

TOTAL: 27

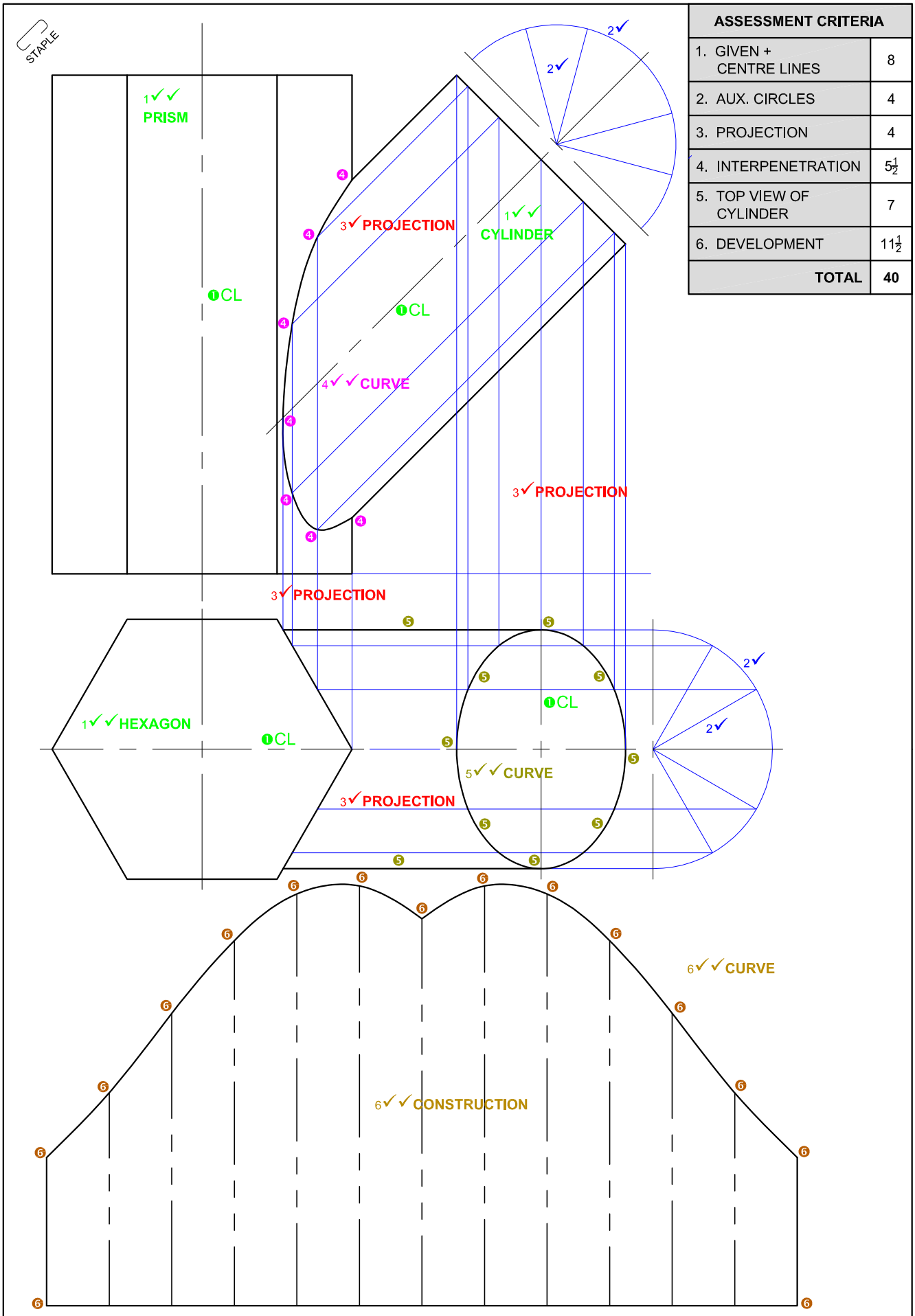

PAPER 1 QUESTION 1
GRADE 12
FEBRUARY/MARCH 2011
MEMORANDUM

ASSESSMENT CRITERIA	
1. GIVEN + CENTRE LINES	8
2. AUX. CIRCLES	4
3. PROJECTION	4
4. INTERPENETRATION	$5\frac{1}{2}$
5. TOP VIEW OF CYLINDER	7
6. DEVELOPMENT	$11\frac{1}{2}$
TOTAL	**40**

PAPER 1 QUESTION 2
GRADE 12
FEBRUARY/MARCH 2011
MEMORANDUM

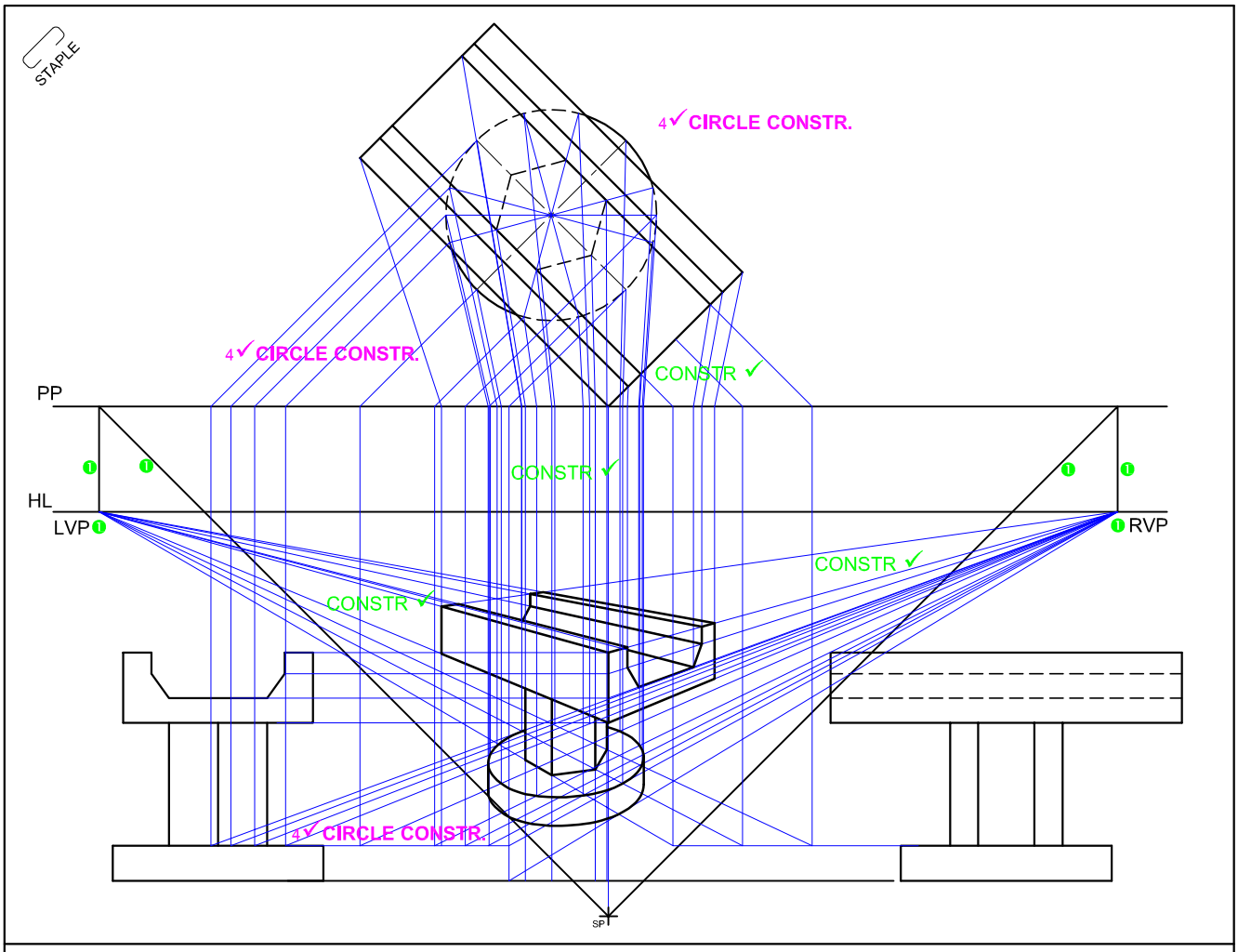

HL

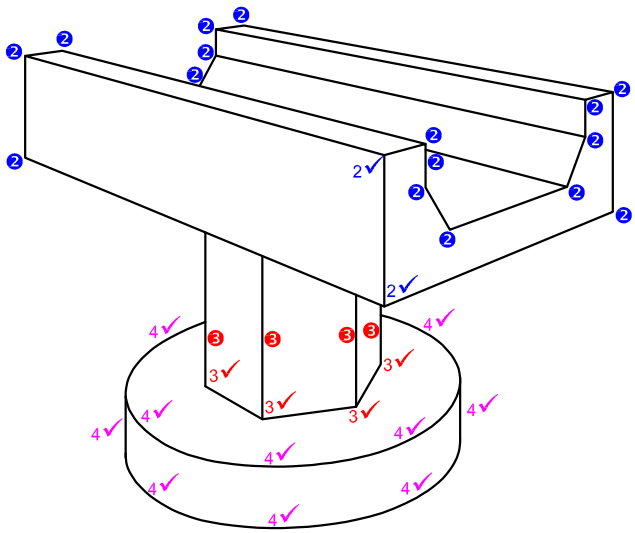

ASSESSMENT CRITERIA	
1. CONSTRUCTION + VPs	7
2. ROAD	10
3. HEXAGONAL PILLAR	6
4. ROUND BASE	13
TOTAL	**36**

GL

SP

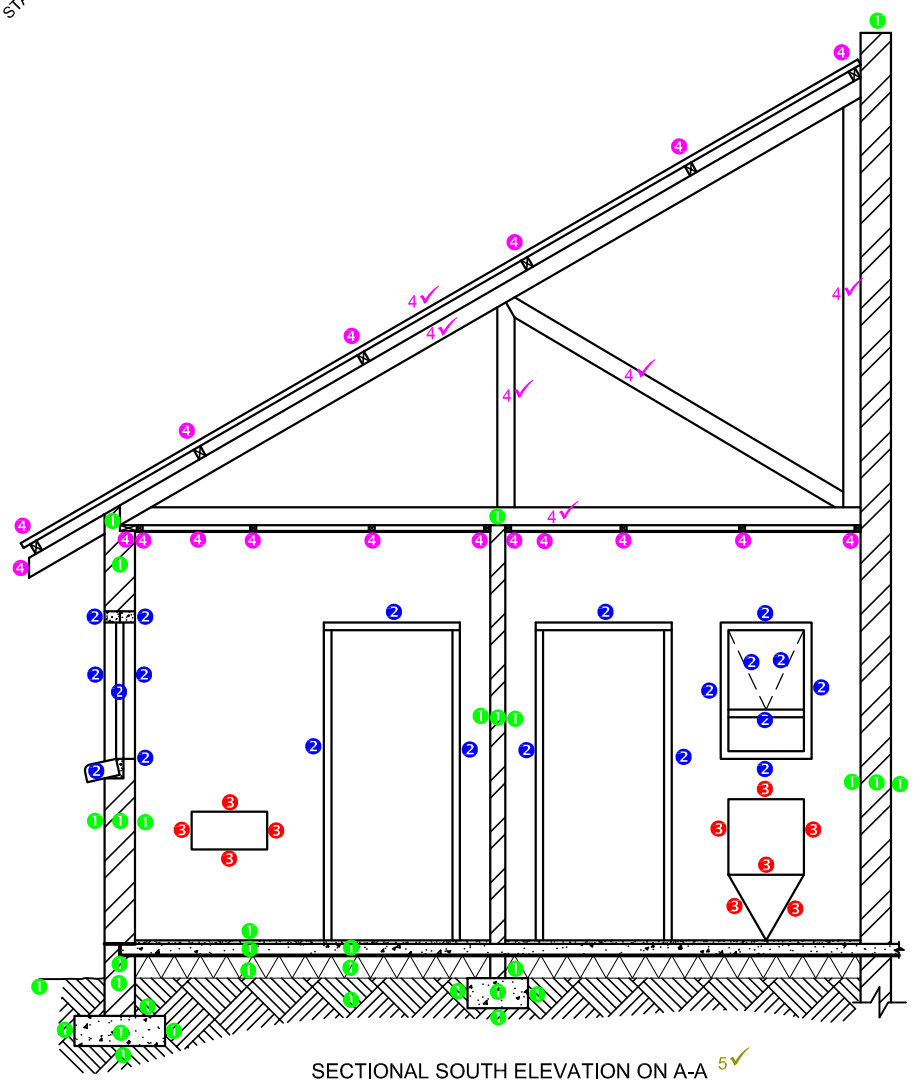

PAPER 1 QUESTION 3
GRADE 12
FEBRUARY/MARCH 2011
MEMORANDUM

Copyright reserved

STAPLE

SECTIONAL SOUTH ELEVATION ON A-A 5✓

SECTIONAL SOUTH ELEVATION	
1. WALLS + HATCHING	16
2. WINDOWS + DOORS	10
3. FIXTURES	5
4. ROOF + CEILING	15
5. LABELS	1
SUBTOTAL	**47**

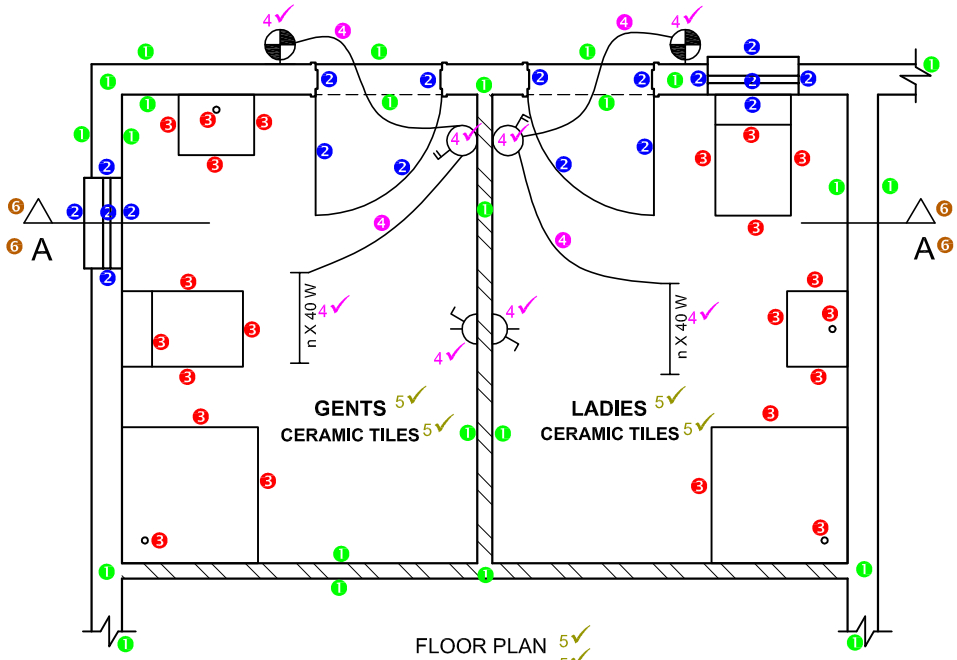

FLOOR PLAN 5✓
SCALE 1 : 50 5✓

PLAN	
1. WALLS + HATCHING	12
2. WINDOWS + DOORS	9
3. FIXTURES	11
4. ELECTRIC	10
5. LABELS	6
6. CUTTING PLANE A-A	2
SUBTOTAL	**50**
TOTAL	**97**

PAPER 1 QUESTION 4
GRADE 12
FEBRUARY/MARCH 2011
MEMORANDUM

Copyright reserved