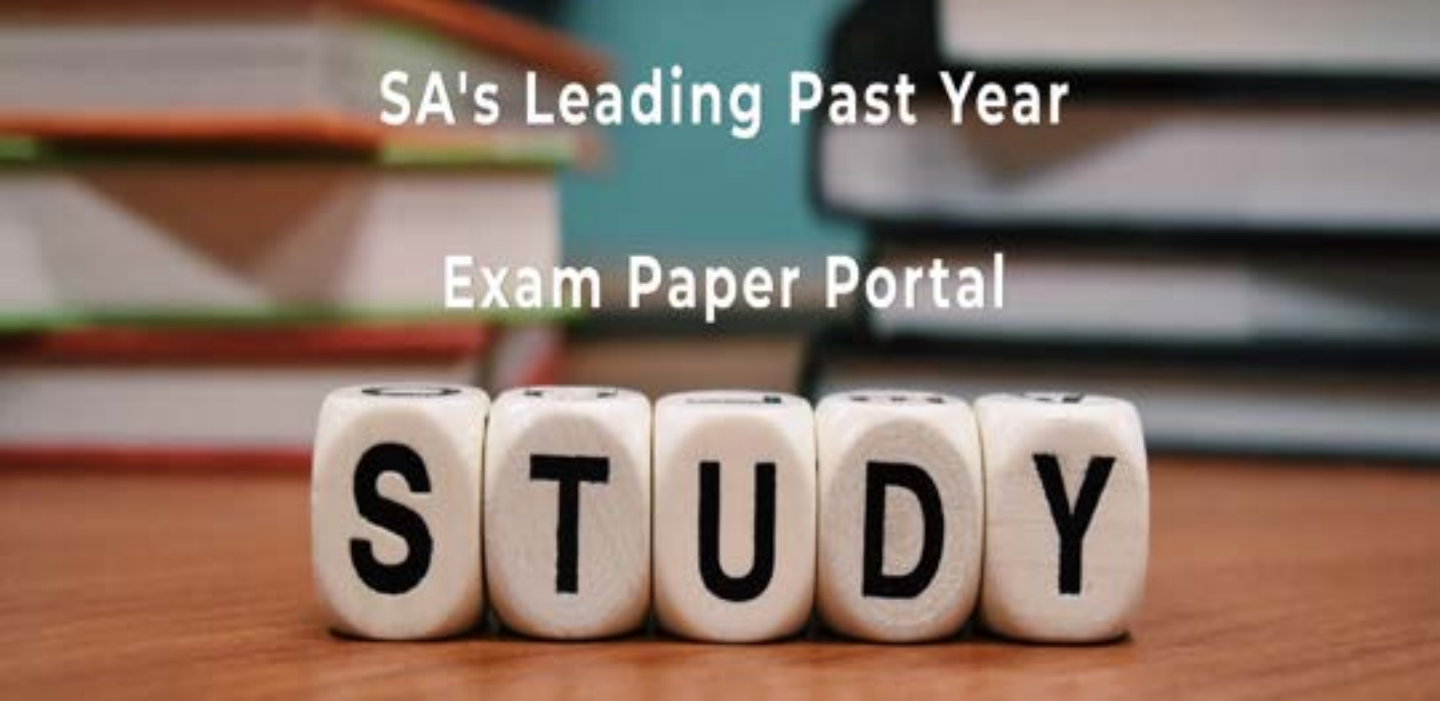

You have Downloaded, yet Another Great Resource to assist you with your Studies ☺

Thank You for Supporting SA Exam Papers

Your Leading Past Year Exam Paper Resource Portal

Visit us @ www.saexampapers.co.za

SA EXAM PAPERS

basic education

Department:
Basic Education
REPUBLIC OF SOUTH AFRICA

SENIOR CERTIFICATE EXAMINATIONS/
NATIONAL SENIOR CERTIFICATE EXAMINATIONS

MATHEMATICAL LITERACY P2

ADDENDUM

2022

This addendum consists of 5 pages with 4 annexures.

Copyright reserved

ANNEXURE A

QUESTION 2.1

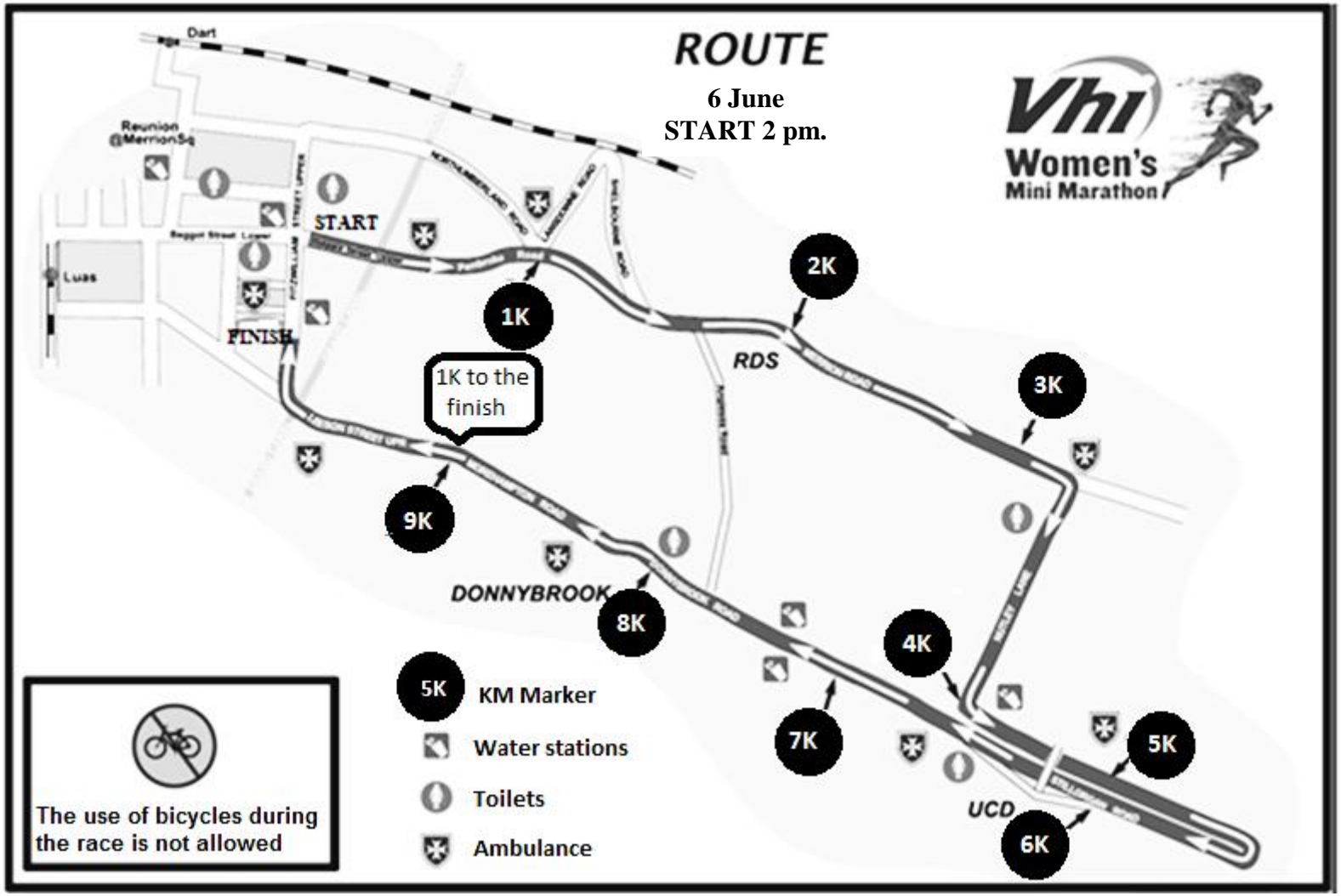

KEY

K	=	1 000 m
	=	Railway line

[Adapted from www.vhiwomensminimarathon.i.e]

ANNEXURE B

QUESTION 2.2

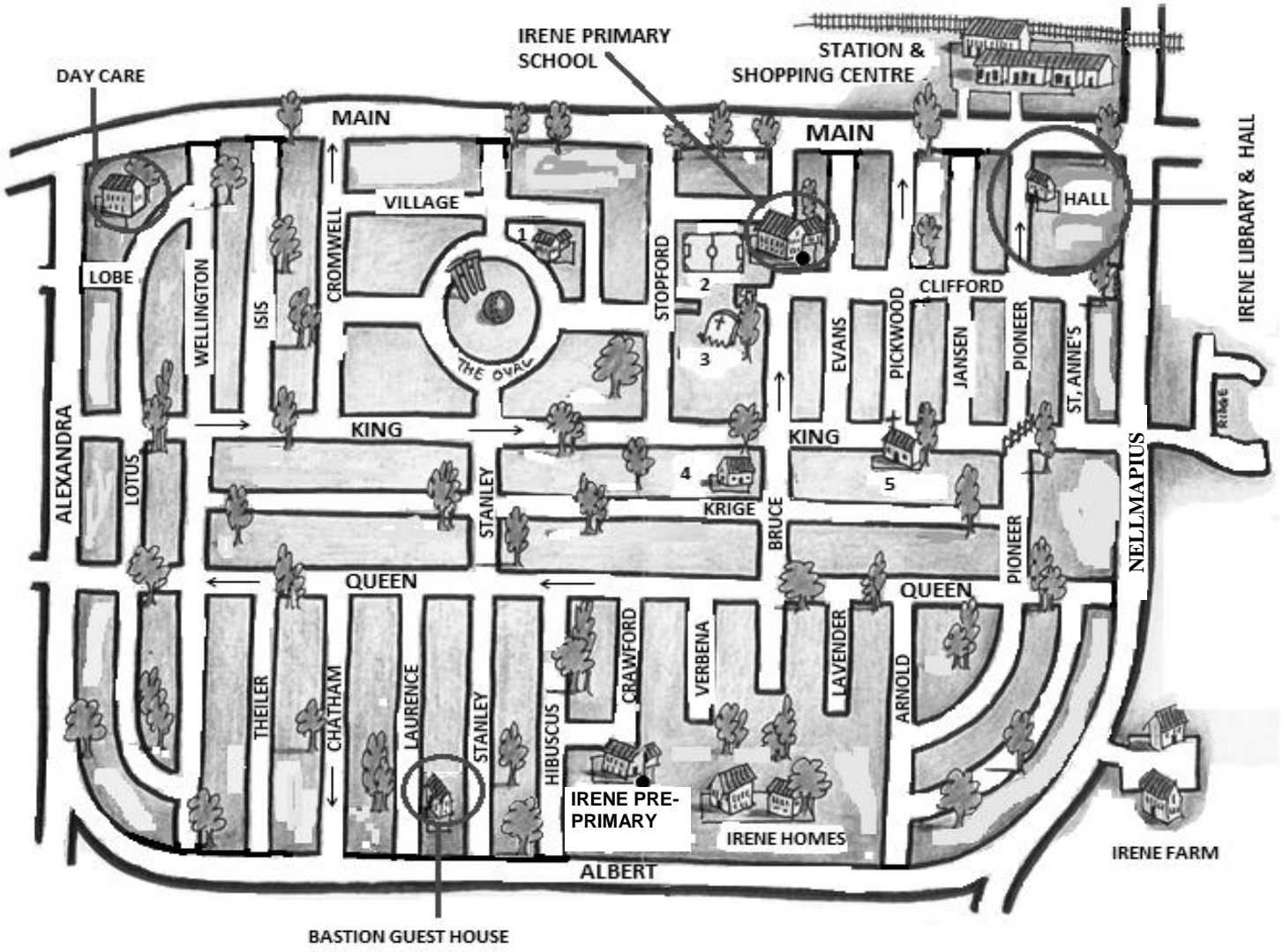

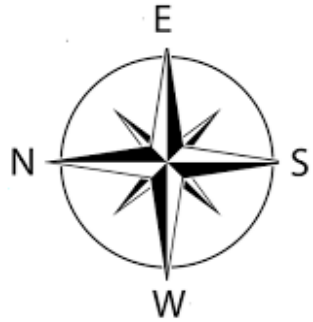

Other places of interest:

1 Colonial Guest House

2 Irene Primary multi-purpose sport field

3 Concentration camp memorial

4 Scout House

5 St Martin's Church

KEY

● Entrance of the school

Railway line

[Adapted from Irenevillagehall.co.za]

ANNEXURE C

QUESTION 4.1

THE SEATING PLAN FOR A CINEMA DURING THE COVID-19 PANDEMIC

SCREEN

A			♿	♿	♿	♿	15	14	X	X	11	10				X	X	5	4				A
B	21	20	X	X	17	16	X	X	13	12	X	X				7	6	X	X				B
C	X	X	19	18	X	X	15	14	X	X	11	10		Aisle		X	X	5	4		Aisle		C
D	21	20	X	X	17	16	X	X	13	12	X	X				7	6	X	X				D
E	X	X	19	18	X	X	15	14	X	X	11	10				X	X	5	4				E
F	21	20	X	X	17	16	X	X	13	12	X	X				7	6	X	X				F
J	X	X	19	X	X	X	15	14	X	X	11	10				X	X	X	X	X	X	X	J
K	21	20	X	X	17	16	X	X	13	12	X	X	X	X	7	6	5	4	3	2	1		K

KEY:

[Source: www.screendaily.com/features/**Hong Kong**]

♿ Wheelchair space

4 Available seat

X Vacant seat

ANNEXURE D

QUESTION 5.2

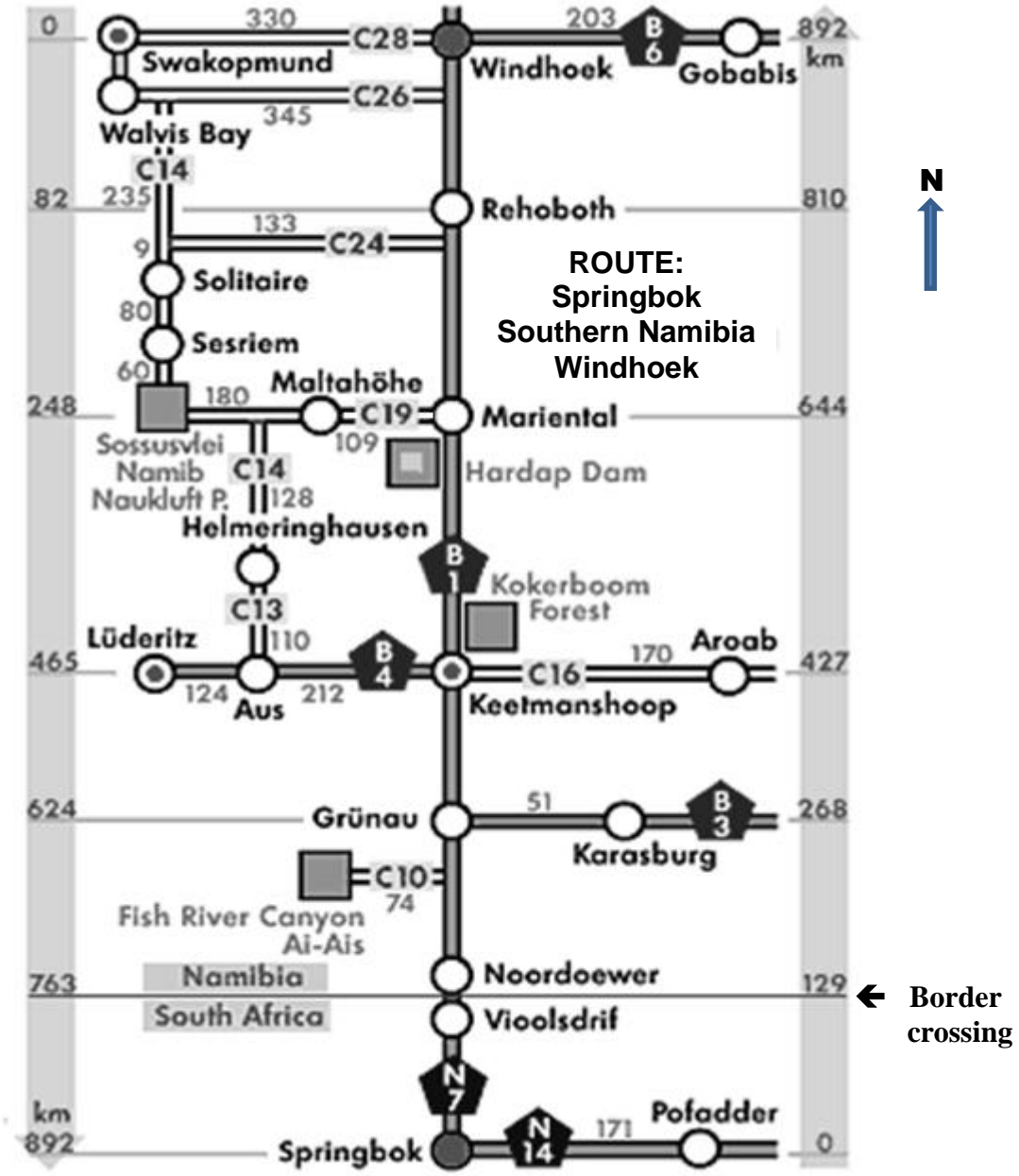

STRIP CHART WITH ROAD DISTANCES IN KILOMETRES (km) FROM WINDHOEK TO SPRINGBOK

KEY

Symbol		Description	Average speed on the road
N or B		National or highway roads	120 km/h
C		Gravel road	80 km/h
		Places of interest	

NB: B1 is a national high way in Namibia.