SA EXAM PAPERS | This past paper was downloaded from saexampapers.co.za

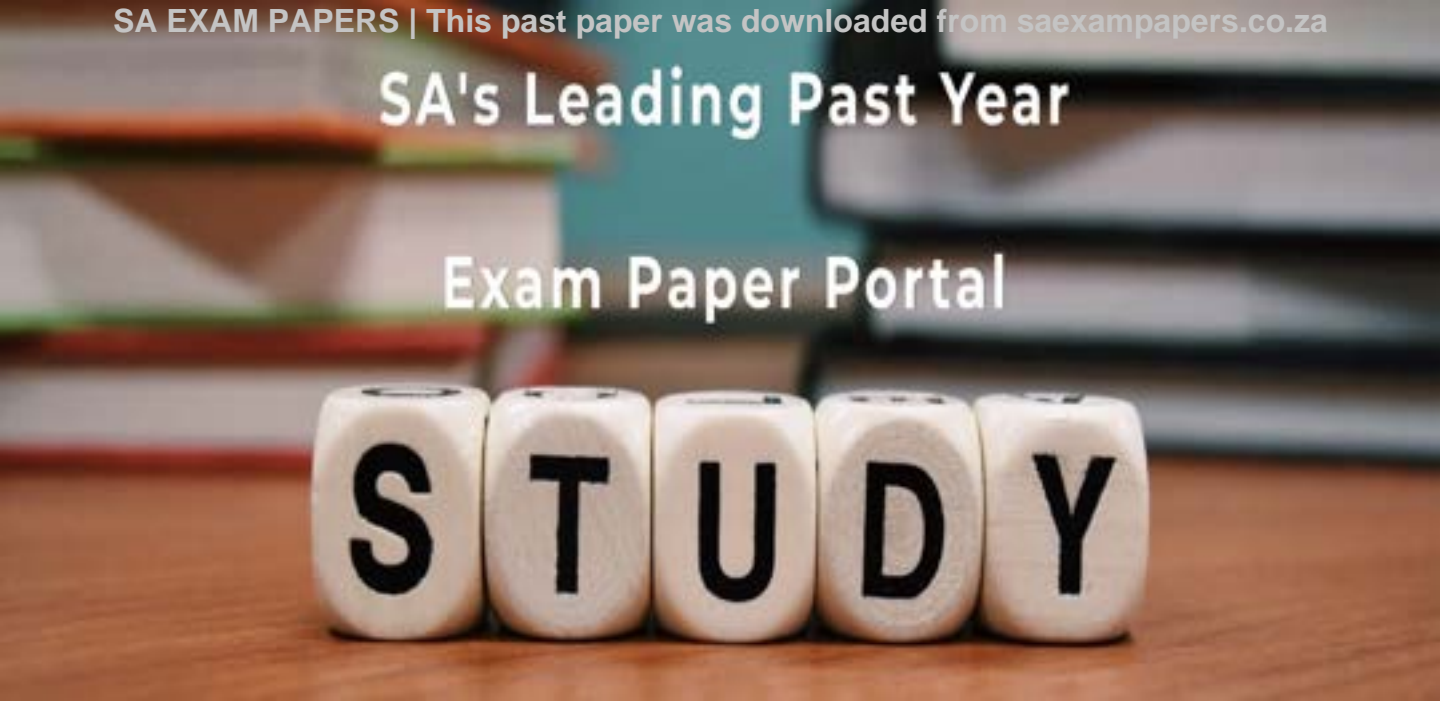

You have Downloaded, yet Another Great Resource to assist you with your Studies ☺

Thank You for Supporting SA Exam Papers

Your Leading Past Year Exam Paper Resource Portal

Visit us @ www.saexampapers.co.za

SA EXAM PAPERS
Proudly South African

SA EXAM PAPERS | This past paper was downloaded from saexampapers.co.za

SOQHAYISA SENIOR SECONDARY

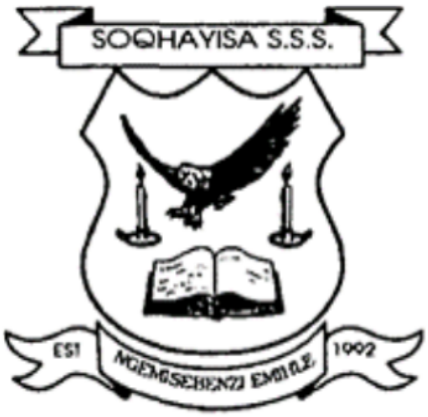

TERM 1
MARCH 2025

Grade 12

TOURISM
QUESTION PAPER

EXAMINOR: MR S. MDISHWA

MODERATOR: MRS N. MTI

MARKS: 100

DURATION: 2 HOURS

THIS QUESTION PAPER CONSISTS OF **10** PAGES

SA EXAM PAPERS
Proudly South African

SA EXAM PAPERS | This past paper was downloaded from saexampapers.co.za

INSTRUCTIONS AND INFORMATION

1. This question paper consists of **FOUR QUESTIONS**, namely

QUESTION	TOPICS	MARKS
1	**Short questions**	20
2	**Domestic, Regional and international Tourism**	30
3	**Map work and Tour Planning**	15
4	**Map work and Tour Planning**	35
TOTAL:		**100**

2. ALL questions are COMPULSORY.
3. Answer ALL the questions on the answer sheet provided.
4. Number the answers correctly according to the numbering system used in this question paper.
5. Draw a neat line after each question.
6. A pocket calculator may be used.
7. Write only in **black** or **blue** ink.
8. Pay attention to spelling and sentence construction.
9. Write neatly and legibly.

SA EXAM PAPERS
Proudly South African

SA EXAM PAPERS | This past paper was downloaded from saexampapers.co.za

QUESTION 1 SHORT QUESTIONS 1.1 **MULTIPLE CHOICE**

Various options are provided as possible answers to the following questions. Choose the answer and write only the letter (A-D) next to the question numbers (1.1.1 to 1.1.5) in the ANSWER BOOK, e.g 1.1.6 D

1.1.1 A budget including 4-star accommodation and semi luxury to personalized services will appeal to:

A Gap year and adventure tourists
B Business and incentive tourists
C Back packers and gap year tourists
D Shopping tourists (1)

1.1.2 The following is a precaution for Malaria:

A 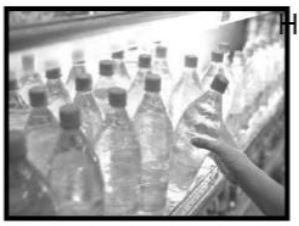 Hand sanitizer

B 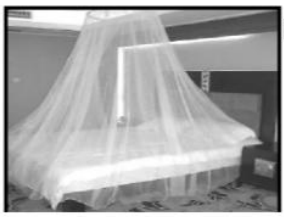 Mosquito nets

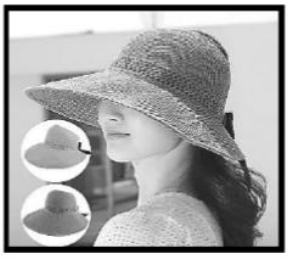

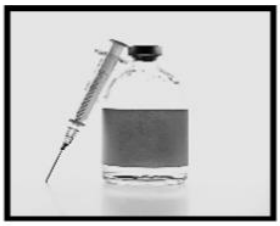

SA EXAM PAPERS
Proudly South African

SA EXAM PAPERS | This past paper was downloaded from saexampapers.co.za

C Sun hat

D Vaccination

(1)

1.1.3 The 2023 Rugby World Cup was held in this country.

A France
B New Zealand
C England
D Japan (1)

1.1.4 The war in Ukraine can be classified as:

A Civil war
B General unrest
C Terrorism
D Political situation (1)

1.1.5 The shooting in Oslo, Norway in June 2022, at an LGBTQ event can be categorized as a/an…

A accident
B strike
C bomb attack
D terrorism attack

(1)
[5]

1.2 Choose ONE word/term for each of the following descriptions by choosing a word/term from the list below. Write only the word/term next to the question numbers (1.2.1 – 1.2.5) in the ANSWER BOOK, e.g. 1.2.6 Canada

Linear route;	Tuberculosis;	Comrades marathon; Lekkeslap;

SA EXAM PAPERS
Proudly South African

SA EXAM PAPERS | This past paper was downloaded from saexampapers.co.za

Covid – 19; Health certificate; Trip advisor; Tour de France; Passport; HIV-AIDS; Circular route; Travel insurance

1.2.1 This document for tourists provides evidence of vaccination against yellow fever.

1.2.2 The App used to book accommodation.

1.2.3 A tour plan that starts in a certain city and ends in the same city.

1.2.4 An airborne lung disease spread by an infected person coughing without covering their mouth

1.2.5 KZN, South Africa is the host of the annual tournament. (5)

1.3 MATCHING ITEMS

Choose a term in COLUMN B that matches the description in COLUMN A. Write only the letter (A – G) next to the question numbers (1.3.1 – 1.3.5) in the ANSWER BOOK, e.g. 1.3.6 H

	COLUMN A DESCRIPTION		COLUMN B TERM
1.3.1	The organisation responsible for declaring endemics.	A	Restricted goods
1.3.2	A global event which was held in South Africa in 2023.	B	G7
1.3.3	Accommodation option when wanting to stay alone in a room even though you are part of a travelling group.	C	World Health Organisation
1.3.4	Goods that are allowed into a country but to a certain limit.	D	UNESCO
1.3.5	Russia is no longer part of this global event.	E	Single supplement
		F	Duty free goods
		G	BRICS summit

(5)

1.4 Determine whether the following are considered *global events, unforeseen circumstances or political situations.* Write only the correct answer next to the question number (1.4.1-1.4.5) in the ANSWER BOOK.

1.4.1 The spread of the Swine Flu across boarders in 2022.

SA EXAM PAPERS
Proudly South African

SA EXAM PAPERS | This past paper was downloaded from saexampapers.co.za

1.4.2 The Cricket World Cup held in Australia.

1.4.3 Nigerian General Elections.

1.4.4 The Air balloon accident in Turkey in October 2022.

1.4.5 The Africa Cup of Nations 2023 held in Ivory Coast. (5)

TOTAL QUESTION 1: 20 MARKS

QUESTION 2: DOMESTIC, REGIONAL, AND INTERNATINAL TOURISM GLOBAL EVENTS, POLITICAL SITUATIONS AND UNFORESEEN OCCURANCES

2.1 Read the following extract and answer the questions that follow.

TOURISM TO ISRAEL COLLAPSES AS WAR RAGES

Amid Israel's ongoing war with the Hamas terrorist organization in the Gaza Strip, tourism is in a state of collapse with a 90% drop in visitors in November, according to Israel's Tourism Ministry.

A mere 38,000 tourists entered Israel last month, compared to 370,000 during the same period last year, the ministry's figures show. Sixteen thousand came from the United States and nearly the same number from Europe.

For now, the majority of the country's 56,000 hotel rooms are being used to house the evacuees, with the government paying the hotels over 1 billion shekels ($273 million) a month for the services. The Israel government wants to give the Tourism industry a boost soon as the area is safe.

2.1.1 Motivate why the war in Israel is categorized as a political situation. (2)

2.1.2 Analyse the tourist visits in Israel during December 2022 as compared to December 2023. (2)

2.1.3 Determine the current main tourism source market for Israel. (2)

SA EXAM PAPERS
Proudly South African

SA EXAM PAPERS | This past paper was downloaded from saexampapers.co.za

2.1.4 Determine which TWO tourism sectors have taken the most strain due to the war. Give an example with each answer. (4)

2.1.5 List ONE strategy on how Israel can increase the tourism visitors when the area is safe. (2)

2.

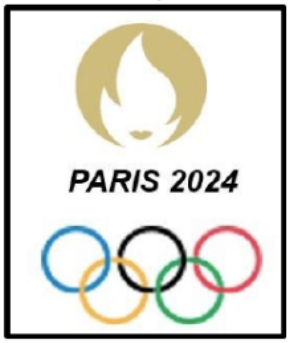

2 Study the extract below and answer the questions that follow.

2.2.1 Briefly explain the concept *global event*. (2)

2.2.2 Discuss TWO criteria to classify an event as a global event. (4)

2.2.3 State the continent and the host country for Paris Olympic Games 2024. (2)

2.2.4 Outline TWO advantages and TWO disadvantages of hosting the Paris Olympic Games. (8)

2.2.5 Determine how often are the summer Olympic games are hosted. (2)

TOTAL QUESTION 2: 30 MARKS

QUESTION 3: MAPWORK AND TOUR PLANNING TOUR PLANNING AND ROUTE PLANNING

3.1 Read the scenario below and answer the question that follow:

Mr. and Mrs. Dube, a retired wealthy couple from Cape Town, wish to travel to Hogsback where they will spend five days. They are travelling with their 6-year-old granddaughter. Their interest includes wildlife and historic sites. Their specification for visiting the Eastern Cape are as follows:

- 5-day trip
- East London car rental/hire(self-drive) at R220.00 per day
- Hotel at R350.00 pp. per night, kids under 12 pay half price.
- Meals R450.00 per day for all the meals
- Shopping R600.00 per day

3.1.1 Classify the type of tourists that the Dube family represents. (2)

3.1.2 Explain why the Dube family needs high standard of services for their holiday. (2)

3.1.3 Calculate the Mr and Mrs Dubes tour budget. Redraw and complete the following table in your answer book.

Attractions include:

- Madonna & the child R220 per adult, R180 per child.
- Zip wire R60 per adult, kids under 12 pay half price.
- Night hike –R40 per adult, kids under 12 pay half price.

SA EXAM PAPERS
Proudly South African

SA EXAM PAPERS | This past paper was downloaded from saexampapers.co.za

EXPENSES	CALCULATION	TOTAL
Transport		
Accommodation		
Meals		
Shopping		
Attractions • Madonna & Child • Zip wire • Night hike		
GRAND TOTAL		

(11)

TOTAL QUESTION 3: 15 MARKS

QUESTION 4: MAPWORK AND TOUR PLANNING, HEALTH, SAFETY AND TRAVEL DOCUMENTATION

SA EXAM PAPERS
Proudly South African

SA EXAM PAPERS | This past paper was downloaded from saexampapers.co.za

4.

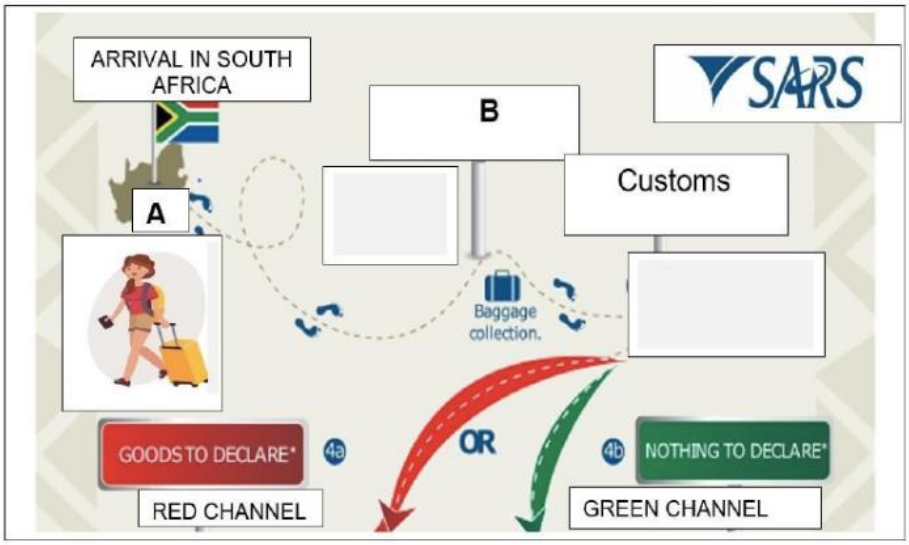

1 Study the scenario and infographic below and answer the questions below.

A group of four events managers will be travelling from Thailand, for a Culture conference in South Africa. They are each carrying the following resources with them in preparation for the conference.

- 10 gift packs with perfumes that are 100ml bottles
- 2 bottles of 750ml Taiwanese wine
- 1 bottle of 750ml spirits
- 1 jar (250ml) of Ta iwanese pickled fish
- R 2000 cash

There is several documentation that managers need to carry that will permit them to do certain things.

EASY STEPS TO FOLLOW WHEN ARRIVING IN SOUTH AFRICA

4.1.1 Name the organisations found at an International Airport labelled B. (2)

4.1.2 Choose any TWO items from the list above that need to pass through the red Channel and ONE item that can pass the green channel. Motivate your THREE choices. (6)

4.1.3 Mention the document that a tourist will need to be able allowed to drive in a foreign country. (2)

4.1.4 Name the organisation that will issue this travel document mention in Q 4.1.3. (2)

4.1.5 Advise a tourist on any TWO safety precautions as they will be driving their car in the streets. (2)

SA EXAM PAPERS
Proudly South African

SA EXAM PAPERS | This past paper was downloaded from saexampapers.co.za

4.2 Study the scenario below and answer the questions that follow.

Jennifer and Abigail are South African citizens who want to travel to Europe in Greece and Hungary. Jenifer will carry her eight months medication supply and Abigail a laptop with a projector. The pair is not too sure whether there are any vaccines they should take before visiting Europe.

4.2.1 Advise them on the following aspects with regards to the applicable regulations when moving through customs when they leave South Africa:

(a) Jennifer's medication (2)
(b) Abigail's laptop and projector (2)

4.2.2 List THREE travel documents that Jennifer and Abigail would need for their trip to Europe. (2)

4.2.3 Advise them where they should go to get the healthcare information. (2)

4.2.4 Explain to them the difference between compulsory and recommended vaccines. (2x2) (4)

4.

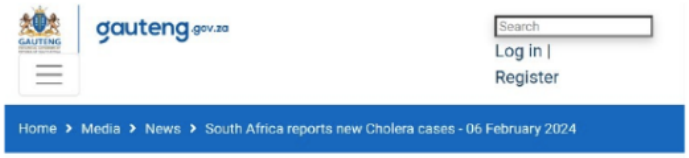

3 Study the following information and answer the questions that follow.

South Africa has recorded at least 46 suspected cholera cases and five laboratory-confirmed cases between 1 January and 1 February 2024. Addressing the media, Health Minister Joe Phaahla revealed that three cases were imported from neighboring Zimbabwe, which has been grappling with a cholera outbreak.

SA EXAM PAPERS
Proudly South African

SA EXAM PAPERS | This past paper was downloaded from saexampapers.co.za

4.3.1 Give TWO symptoms a tourist who has contracted Cholera while visiting. (2)

4.

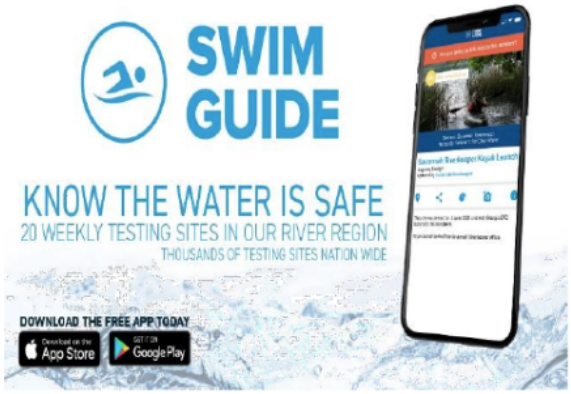

4 Read the information below and answer questions that follow:

Center for Disease Control

Can I Swim Here?

App developed to help prevent travelers from contracting water borne diseases.

Select the country you are visiting and where you are planning to have water -based activities like bathing, paddling, swimming and the App will tell you if it is safe.

4.4.1 Identify ONE travel related diseases that this App could help detect. (2)

4.4.2 Suggest TWO precautions that the App can give to tourists to prevent getting the disease mentioned in 4.4.1. (4)

TOTAL QUESTION 4: 35 MARKS

GRAND TOTAL: 100 MARKS

SA EXAM PAPERS
Proudly South African